Subtraction Facts: Skill 1-3B

Subtracting from 1, 2, and 3

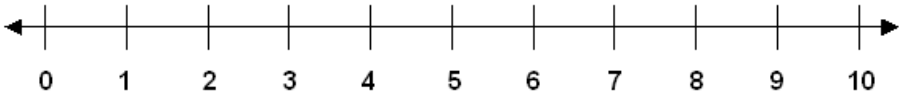

Directions: Subtract. Use the number line to count back to subtract.

(subtract with pictures on pages 4-5)

1.

1	1	2	2	2
– 0	– 1	– 0	– 1	– 2

2.

1	2	3	2	2
– 0	– 2	– 3	– 0	– 2

3.

3	3	3	2	1
– 0	– 1	– 3	– 0	– 1

4.

2	3	3	2	2
– 1	– 0	– 1	– 2	– 1

Copyright © FreeMathProgram.com All rights reserved.

Subtraction Facts: Skill 1-3B

Subtracting from 1, 2, and 3

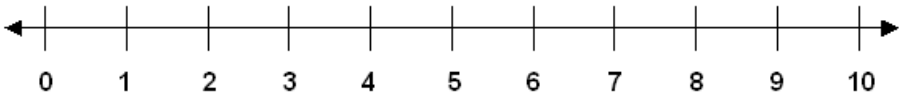

Directions: Subtract. Use the number line to count back to subtract.

(subtract with pictures on pages 4-5)

1.

3	2	3	1	1
– 0	– 1	– 2	– 1	– 0

2.

2	3	2	2	3
– 2	– 3	– 0	– 1	– 2

3.

2	3	3	3	3
– 0	– 0	– 2	– 3	– 1

4.

3	3	1	1	2
– 1	– 0	– 1	– 0	– 1

Copyright © FreeMathProgram.com All rights reserved.

Subtraction Facts: Skill 1-3B

Subtracting from 1, 2, and 3

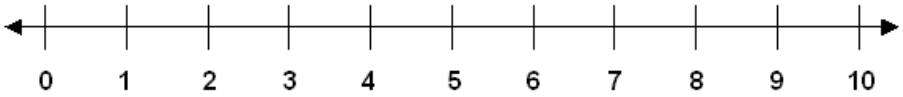

Directions: Subtract. Use the number line to count back to subtract.
(subtract with pictures on pages 4-5)

1.

1 – 0 = 1 – 1 = 2 – 0 = 2 – 1 =

2.

3 – 3 = 1 – 0 = 3 – 3 = 2 – 2 =

3.

2 – 2 = 3 – 0 = 3 – 1 = 3 – 2 =

4.

1 – 0 = 1 – 1 = 2 – 2 = 3 – 2 =

5.

2 – 0 = 3 – 1 = 1 – 1 = 3 – 2 =

6.

2 – 2 = 3 – 2 = 2 – 0 = 1 – 1 =

7

1 – 0 = 3 – 3 = 3 – 1 = 2 – 0 =

Copyright © FreeMathProgram.com All rights reserved.

Name _____ Date _____

Subtraction Facts: Skill 1-3B

Subtracting from 1, 2, and 3

Directions: Subtract. Cross out pictures to subtract.

1.

1 – 0 =	1 – 1 =	2 – 0 =

2.

3 – 1 =	3 – 2 =	3 – 3 =

3.

2 – 1 =	2 – 2 =	3 – 3 =

4.

2 – 2 =	2 – 1 =	1 – 0 =

5.

1 – 1 =	3 – 3 =	2 – 0 =

Copyright © FreeMathProgram.com All rights reserved.

Subtraction Facts: Skill 1-3B

Subtracting from 1, 2, and 3

Directions: Subtract. Cross out pictures to subtract.

1.

3 – 2 =	2 – 0 =	3 – 1 =

2.

3 – 2 =	3 – 3 =	2 – 2 =

3.

1 – 1 =	3 – 2 =	3 – 1 =

4.

3 – 0 =	2 – 2 =	2 – 1 =

5.

2 – 0 =	1 – 1 =	2 – 0 =

Copyright © FreeMathProgram.com All rights reserved.

Answer Key: Skill 1-3B

Page 1

1.	1	0	2	1	0
2.	1	0	0	2	0
3.	3	2	0	2	0
4.	1	3	2	0	1

Page 2

1.	3	1	1	0	1
2.	0	0	2	1	1
3.	2	3	1	0	2
4.	2	3	0	1	1

Page 3

1.	1	0	2	1
2.	0	1	0	0
3.	0	3	2	1
4.	1	0	0	1
5.	2	2	0	1
6.	0	1	2	0
7.	1	0	2	2

Page 4

1.	1	0	2
2.	2	1	0
3.	1	0	0
4.	0	1	1
5.	0	0	2

Page 5

1.	1	2	2
2.	1	0	0
3.	0	1	2
4.	3	0	1
5.	2	0	2

Copyright © FreeMathProgram.com All rights reserved.