Name _____ Date _____ 

# Money

Skill 1- 21F

**Dimes and Pennies**

**Directions:** Count the coins. Write the amount and the cent symbol on the price tag.

Example

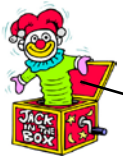


11¢

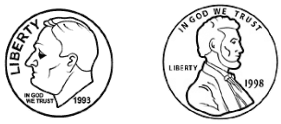

**1.**

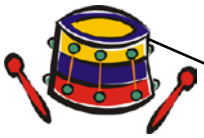

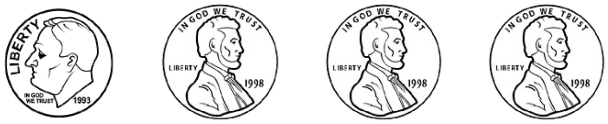

**2.**

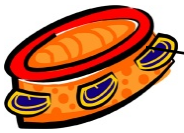

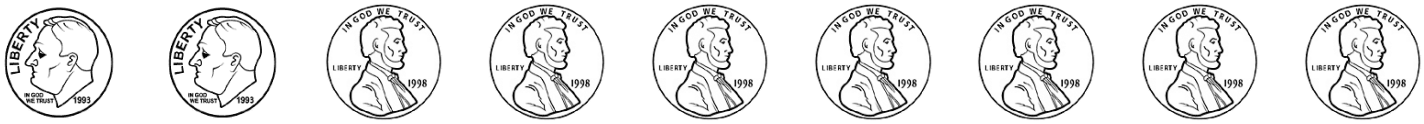

**3.**

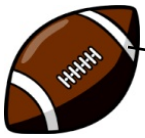

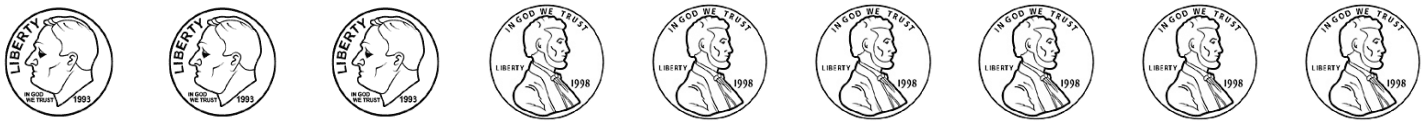

**4.**

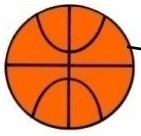

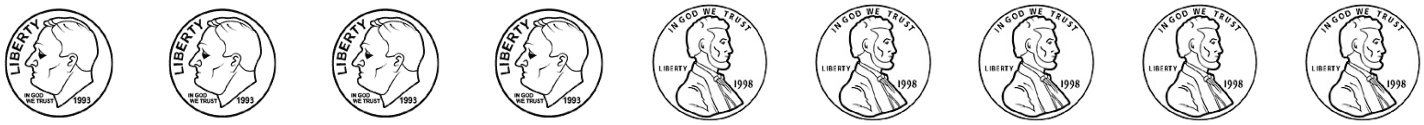

Copyright © freemathprogram.com All rights reserved.

Name _____ Date _____ 

# Money

Skill 1- 21F

**Dimes and Pennies**

**Directions:** Count the coins. Write the amount and the cent symbol on the price tag.

**5.**

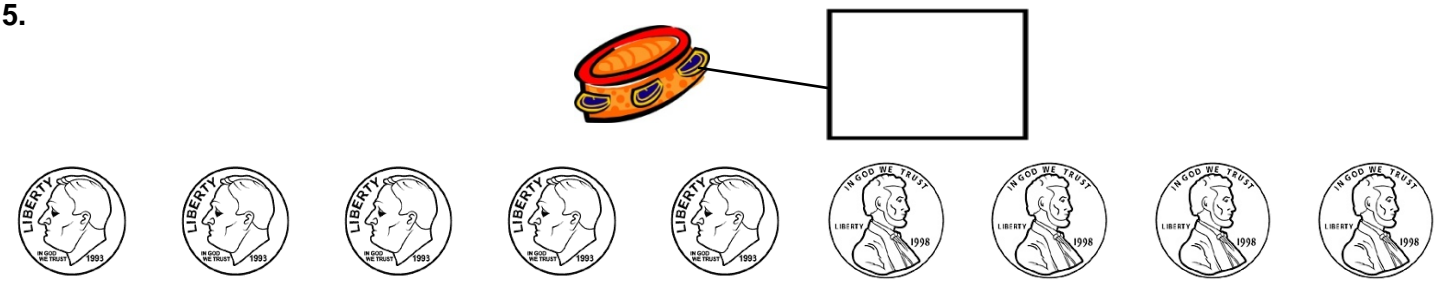

**6.**

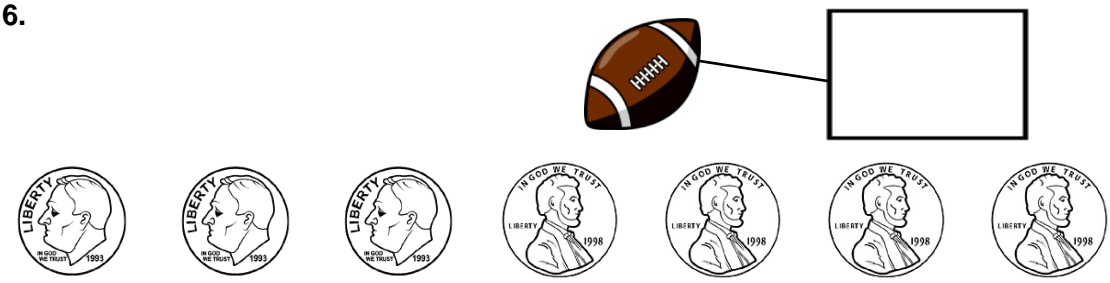

**7.**

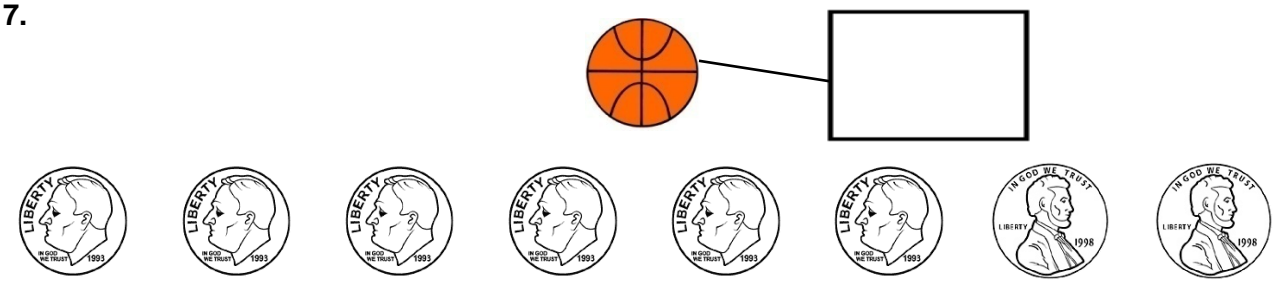

**8.**

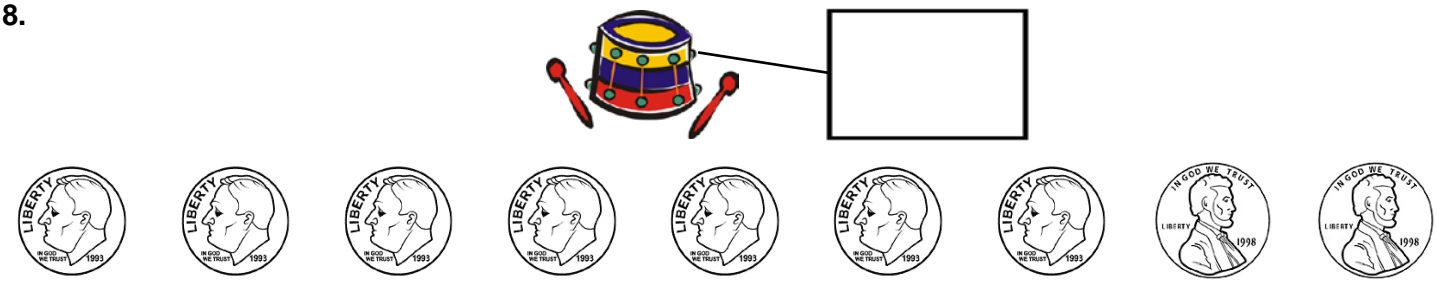

Copyright © freemathprogram.com All rights reserved.

# Money

Skill 1- 21F

**Dimes, Nickels and Pennies**

**Directions:** Count the coins. Write the amount and the cent symbol on the price tag.

**9.**

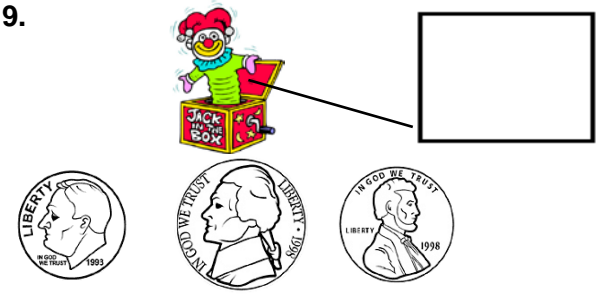


**10.**

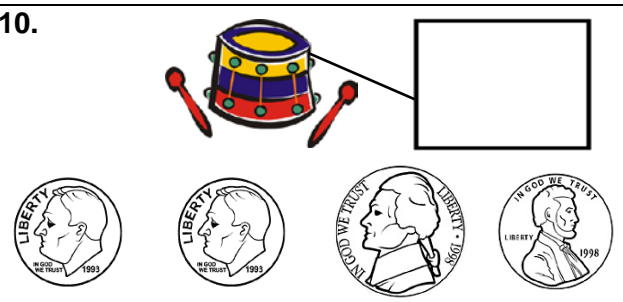

**11.**

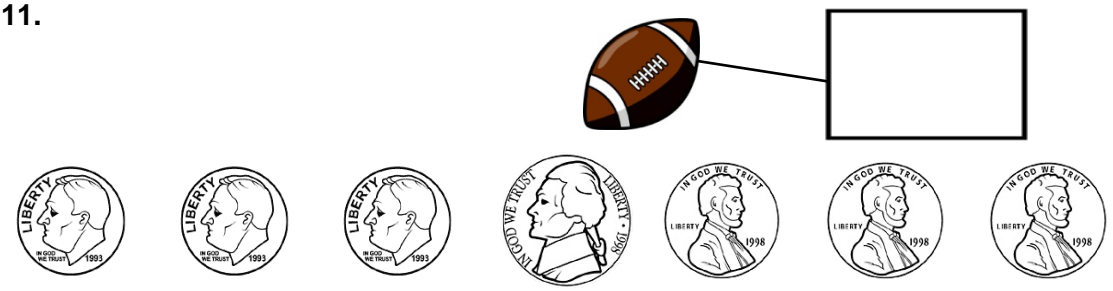

**12.**

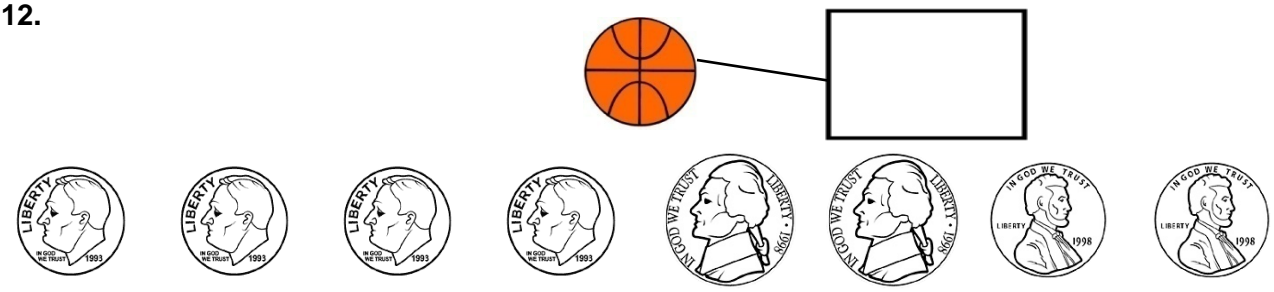

**13.**

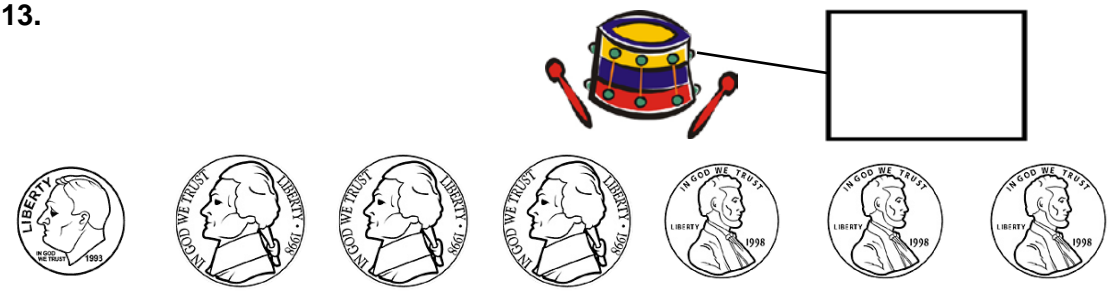

Copyright © freemathprogram.com All rights reserved.

# Answer Key
Skill 1-21F

Pg 1

**1**. 13¢ **2**. 27¢ **3**. 36¢ **4**. 45¢

Pg 2

**5**. 54¢ **6.** 34¢ **7.** 62¢ **8.** 72¢

Pg 3

**9.** 16¢ **10.** 26¢ **11.** 38¢ **12.** 52¢ **13.** 28¢

Copyright © freemathprogram.com All rights reserved.