Name _____ Date _____

Skill 2 -17C: Measurement

Length in Centimeters

Directions: About how many centimeters long is the line above the ruler?

1.

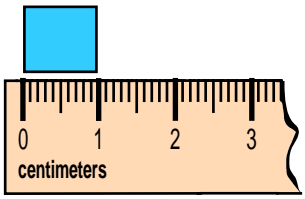

about _____ centimeters

2.

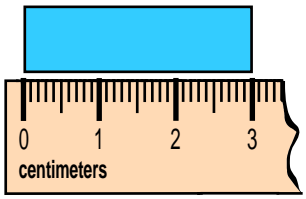

about _____ centimeters

3.

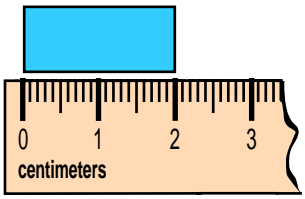

about _____ centimeters

4.

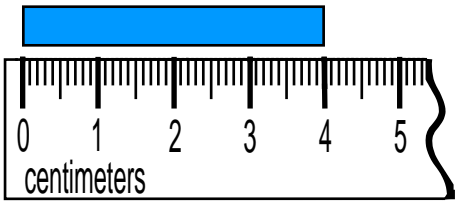

about _____ centimeters

5.

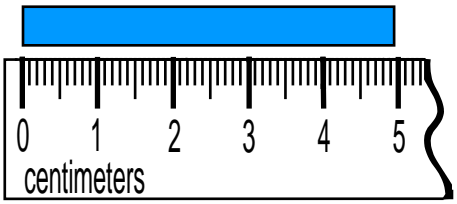

about _____ centimeters

6.

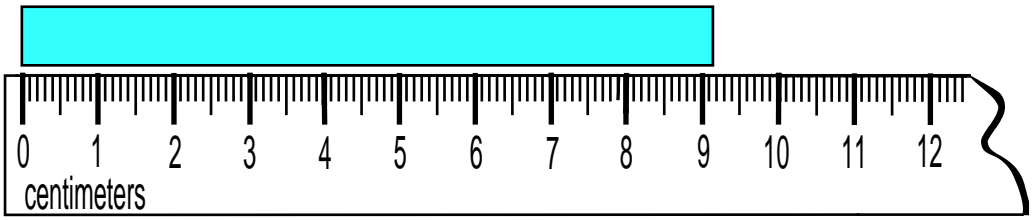

about _____ centimeters

7.

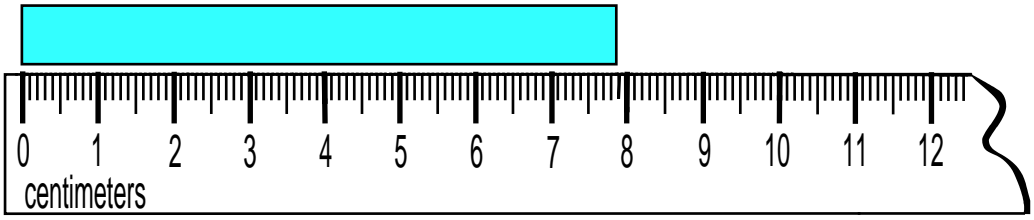

about _____ centimeters

Copyright © FreeMathProgram.com All rights reserved.

Name _____ Date _____

Skill 2 -17C: Measurement

Length in Centimeters

Directions: About how many centimeters long is the line above the ruler?

8.

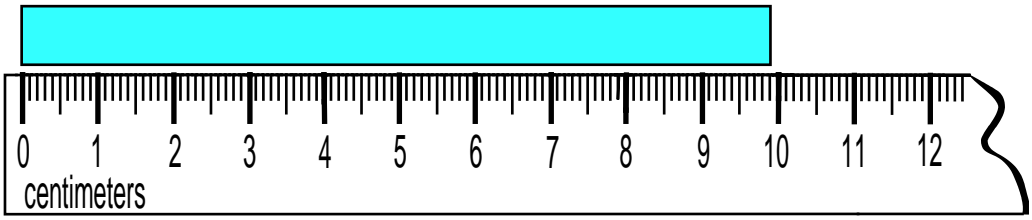

about _____ centimeters

9.

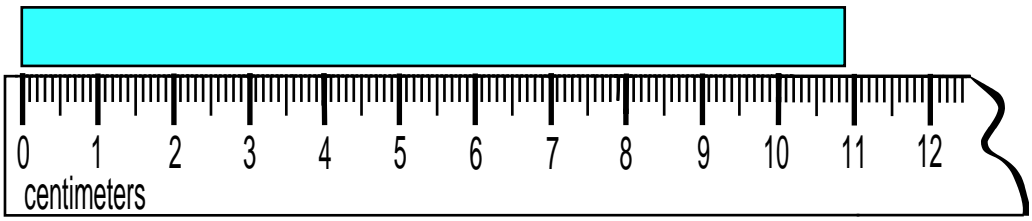

about _____ centimeters

10.

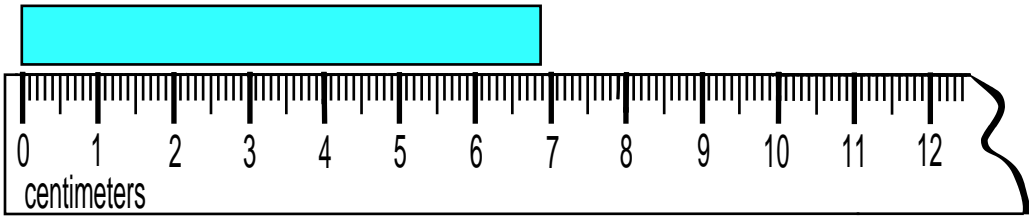

about _____ centimeters

11.

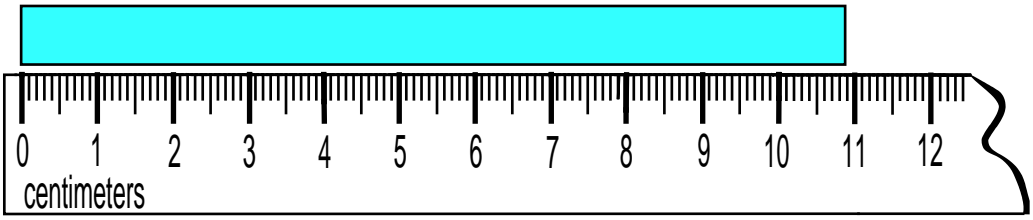

about _____ centimeters

Copyright © FreeMathProgram.com All rights reserved.

Answer Key

Skill 2 -17C

Page 1

1.1 **2**. 3 **3**. 2 **4**. 4 **5**. 5 **6**. 9 **7**. 8

Page 2

8. 10 **9.** 11 **10**. 7 **11**. 11