Name _____ Date _____

FreeMathProgram.com

Geometry
Skill 2 - 20D

Congruence

Congruent shapes have the same size and same shape.

Example

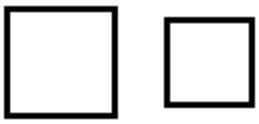

Are the shapes congruent?

Answer: No. The squares are the same shape but not the same size.

Directions: Are the shapes congruent? Circle yes or no.

1.

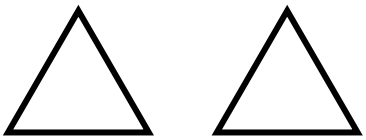

yes no

2.

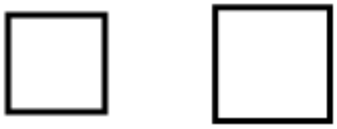

yes no

3.

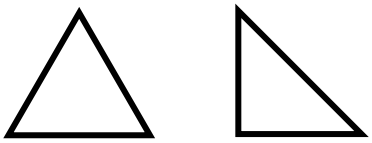

yes no

4.

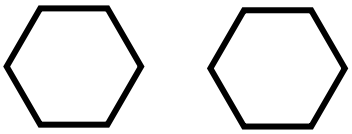

yes no

5.

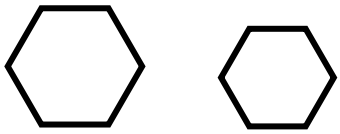

yes no

6.

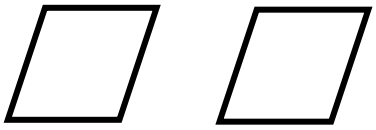

yes no

7.

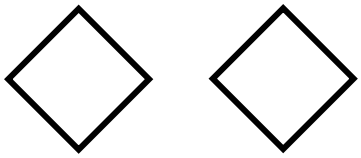

yes no

8.

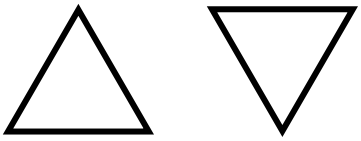

yes no

9.

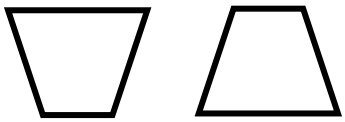

yes no

Name _____ Date _____

Geometry
Skill 2 - 20D

Congruence

Congruent shapes have the same size and same shape.

Directions: Are the shapes congruent? Circle yes or no.

10.

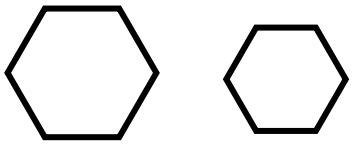

yes no

11.

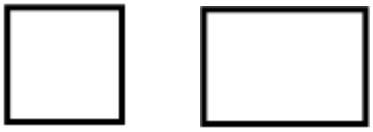

yes no

12.

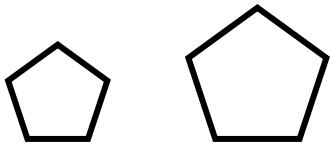

yes no

13.

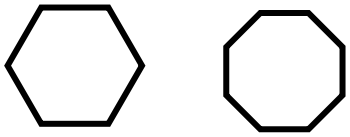

yes no

14.

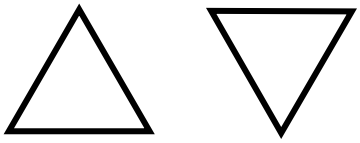

yes no

15.

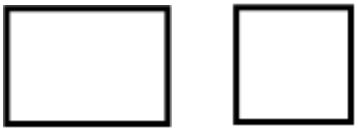

yes no

16.

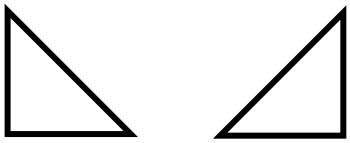

yes no

17.

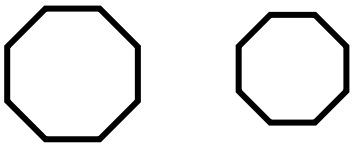

yes no

18.

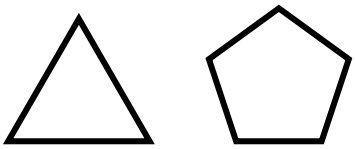

yes no

19.

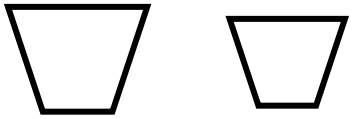

yes no

20.

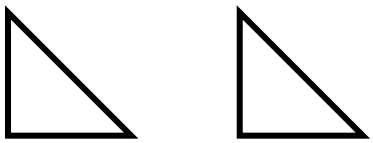

yes no

21.

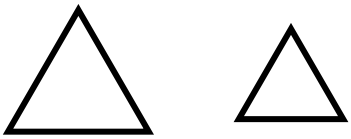

yes no

Copyright © FreeMathProgram.com All rights reserved.

Name _____ Date _____

Geometry
Skill 2 - 20D

Congruence

Congruent shapes have the same size and same shape.

Directions: Are the shapes congruent? Circle yes or no.

22.

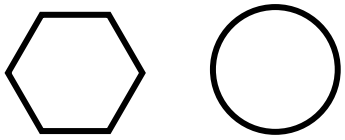

yes no

23.

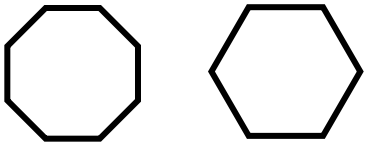

yes no

24.

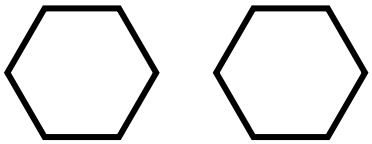

yes no

Directions: Look at the shape on the left. Find the shape that is congruent from the 3 choices A, B, or C.

25.

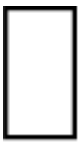

A.

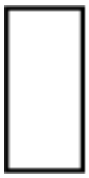

B.

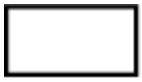

C.

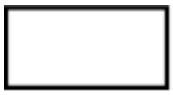

26.

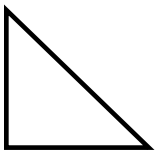

A.

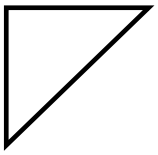

B.

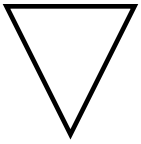

C.

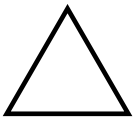

27.

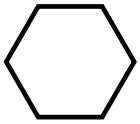

A.

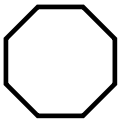

B.

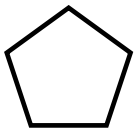

C.

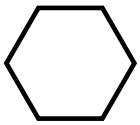

Copyright © FreeMathProgram.com All rights reserved.

Name _____ Date _____

Geometry
Skill 2 - 20D

Congruence

Directions: Look at the shape on the left. Find the shape that is congruent from the 3 choices A, B, or C.

28.	**A.**	**B.**	**C.**
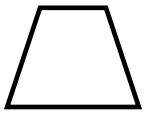	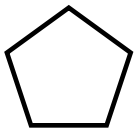	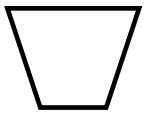	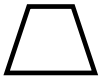

29.	**A.**	**B.**	**C.**
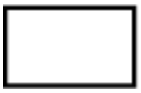	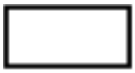	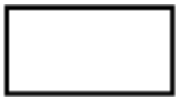	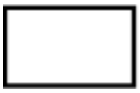

30.	**A.**	**B.**	**C.**
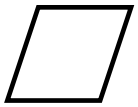	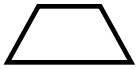	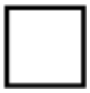	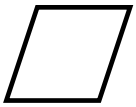

31.	**A.**	**B.**	**C.**
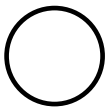	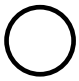	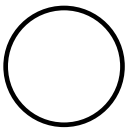	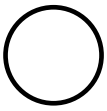

32.	**A.**	**B.**	**C.**
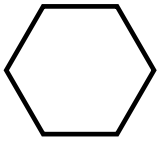	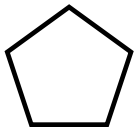	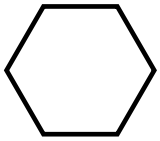	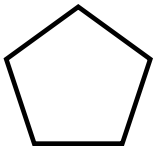

33.	**A.**	**B.**	**C.**
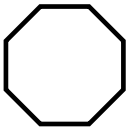	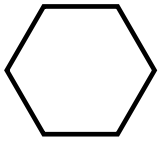	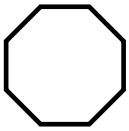	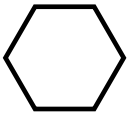

Copyright © FreeMathProgram.com All rights reserved.

Name _____ Date _____

Geometry
Skill 2 - 20D

Congruence

Directions: Look at the shape on the left. Find the shape that is congruent from the 3 choices A, B, or C.

34.	**A.**	**B.**	**C.**
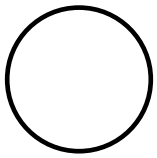	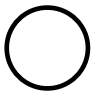	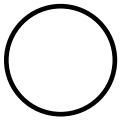	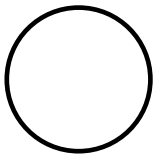

35.	**A.**	**B.**	**C.**
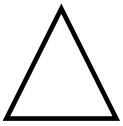	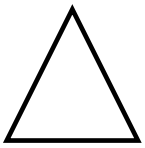	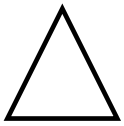	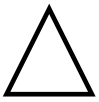

36.	**A.**	**B.**	**C.**
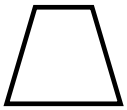	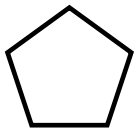	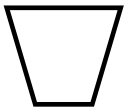	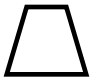

37.	**A.**	**B.**	**C.**
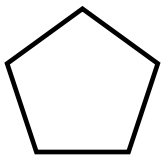	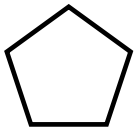	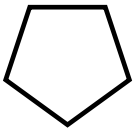	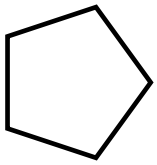

38.	**A.**	**B.**	**C.**
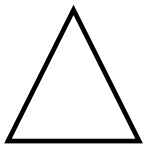	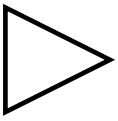	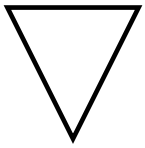	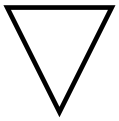

39.	**A.**	**B.**	**C.**
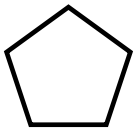	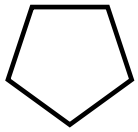	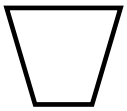	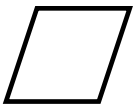

Copyright © FreeMathProgram.com All rights reserved.

Answer Key
Skill 2 - 20D

1.	yes	**2.**	no	**3.**	no
4.	yes	**5.**	no	**6.**	yes
7.	yes	**8.**	yes	**9.**	yes
10.	no	**11.**	no	**12.**	no
13.	no	**14.**	yes	**15.**	no
16.	yes	**17.**	no	**18.**	no
19.	no	**20.**	yes	**21.**	no
22.	no	**23.**	no	**24.**	yes
25.	B	**26.**	A	**27.**	C
28.	B	**29.**	C	**30.**	C
31.	C	**32.**	B	**33.**	B
34.	C	**35.**	B	**36.**	B
37.	C	**38.**	B	**39.**	A