Name _____ Date _____

Fractions

Skill 2 - 25A

Halves

Directions: Circle the shapes that have 2 equal parts.

1.

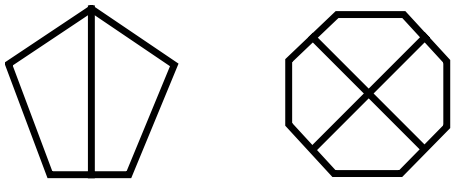

2.

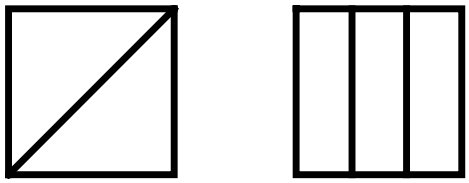

3.

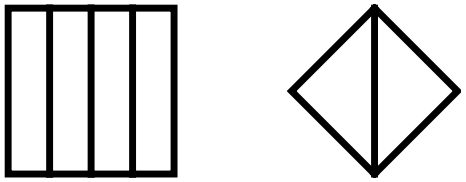

4.

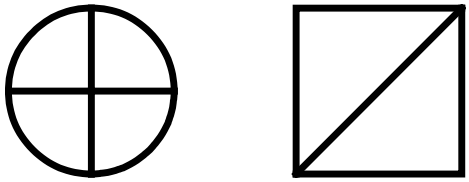

5.

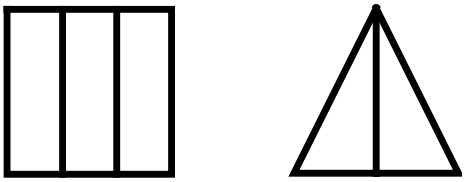

6.

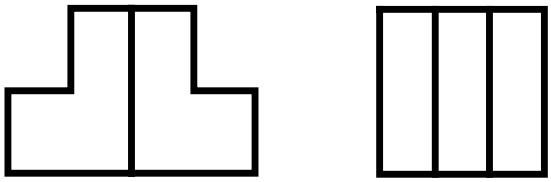

7.

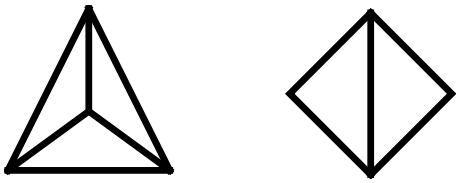

8.

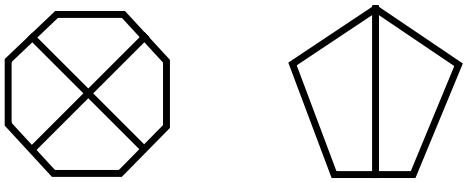

9.

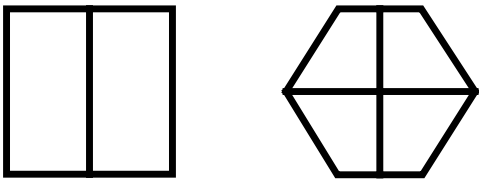

10.

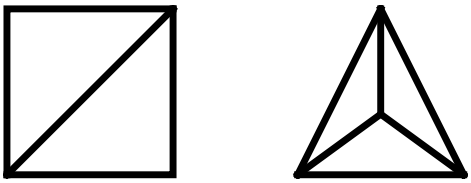

11.

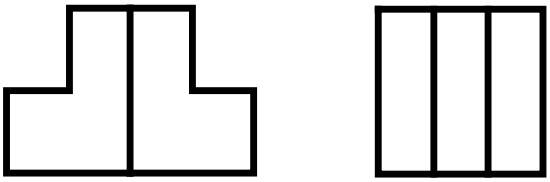

12.

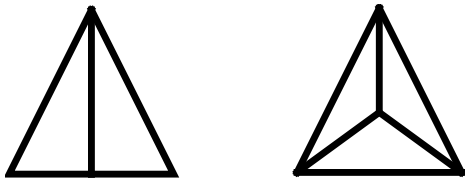

Copyright © FreeMathProgram.com All rights reserved.

Name _____ Date _____

Fractions

Skill 2 - 25A

Halves

Directions: Circle the shapes that have 2 equal parts.

13.

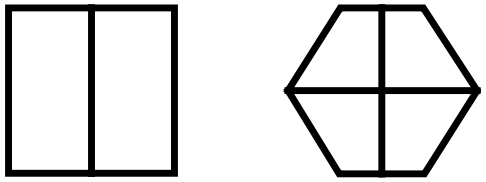

14.

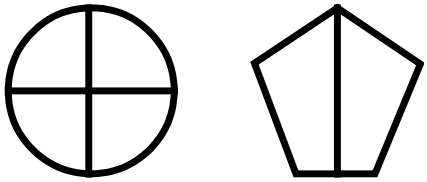

15.

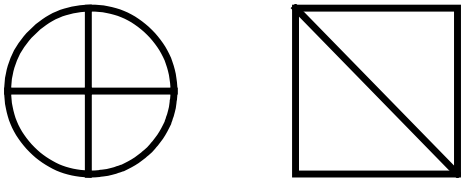

16.

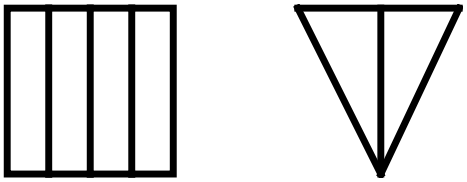

17.

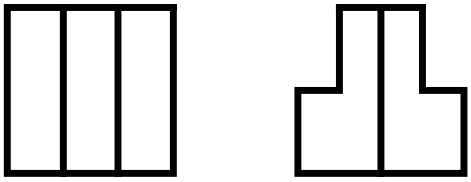

18.

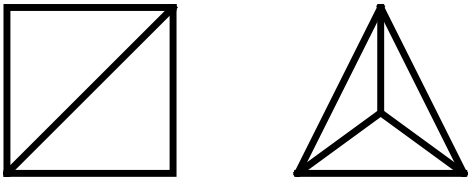

19.

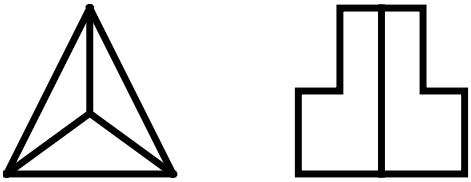

20.

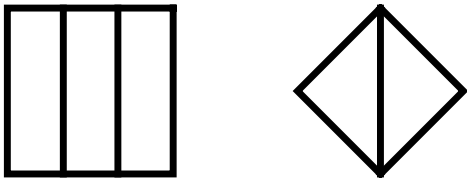

21.

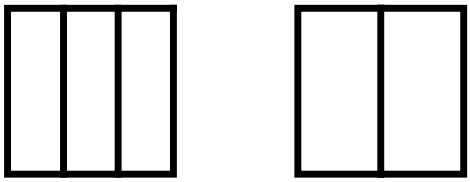

22.

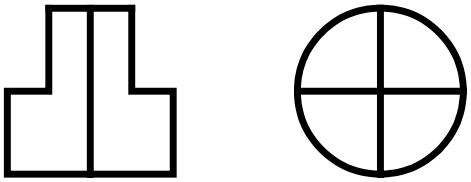

23.

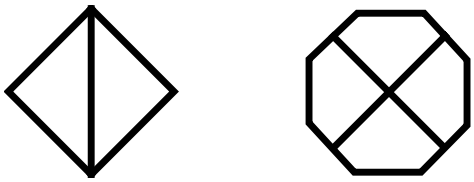

24.

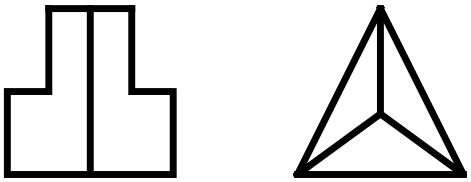

Copyright © FreeMathProgram.com All rights reserved.

Answer Key
Skill 2 - 25A

1. 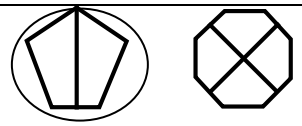	2. 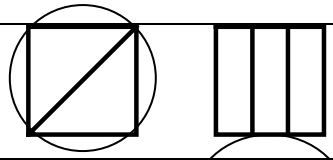
3. 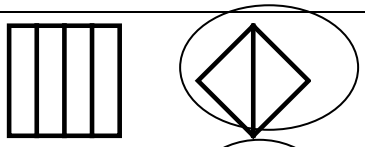	4. 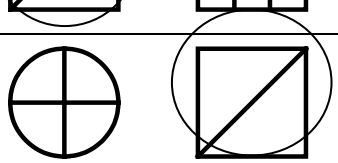
5. 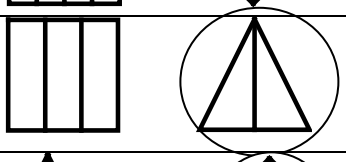	6. 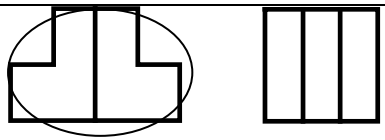
7. 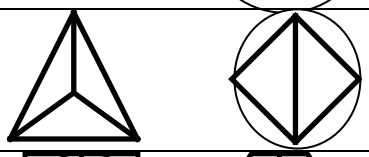	8. 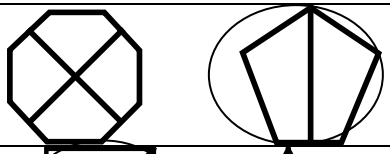
9. 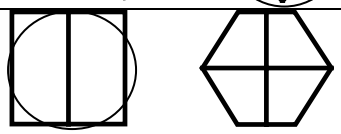	10. 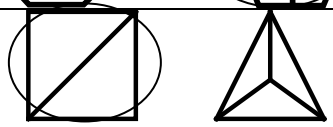
11. 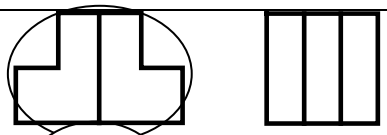	12. 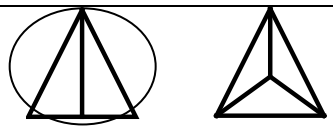
13. 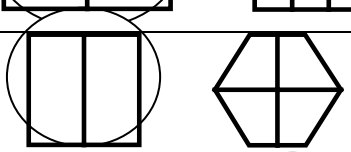	14. 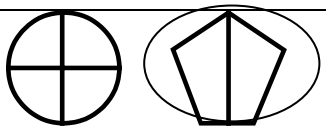
15. 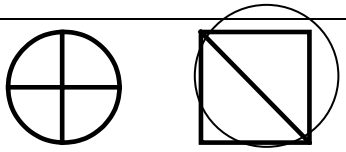	16. 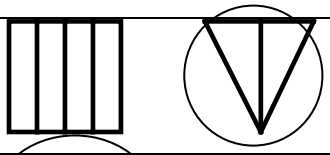
17. 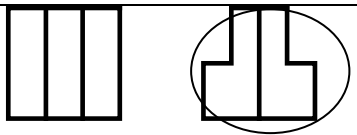	18. 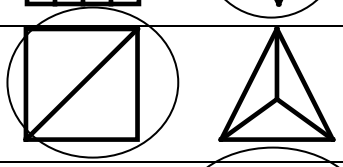
19. 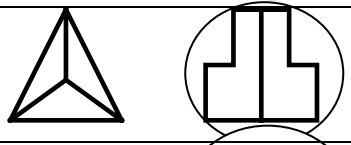	20. 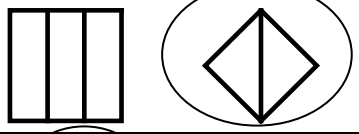
21. 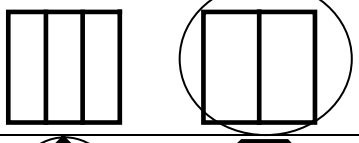	22. 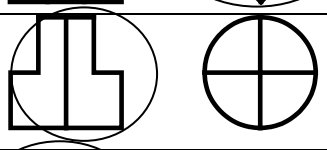
23. 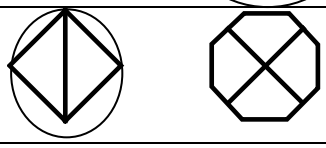	24. 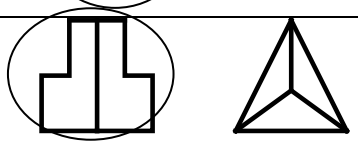

Copyright © FreeMathProgram.com All rights reserved.