Name _____ Date _____

Measurement

Skill 3 - 21B

Length in Nonstandard Units

Estimate, then measure.

1.

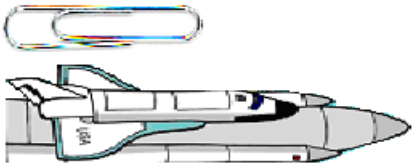

Estimate: About how many paper clips long is the toy space shuttle?
Measure: Use a small paper clip to measure how many paper clips long the shuttle is.

Estimate: The shuttle is about _____ paper clips long.

Measure: The shuttle is about _____ paper clips long.

2.

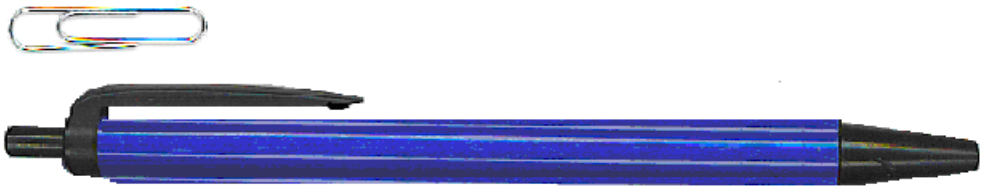

Estimate: About how many paper clips long is the pen?
Measure: Use a small paper clip to measure how many paper clips long the pen is.

Estimate: The pen is about _____ paper clips long.

Measure: The pen is about _____ paper clips long.

3.

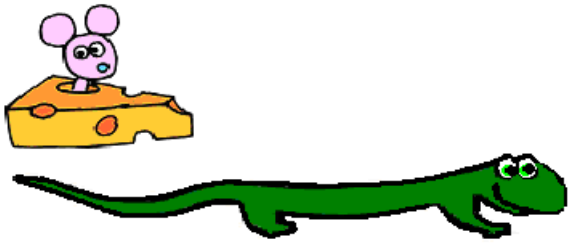

About how many pieces of cheese long is the lizard?

A. about 2 pieces **B.** about 3 pieces **C.** about 6 pieces **D.** about 12 pieces

Copyright © FreeMathProgram.com All rights reserved.

Measurement

Skill 3 - 21B

Length in Nonstandard Units

4.

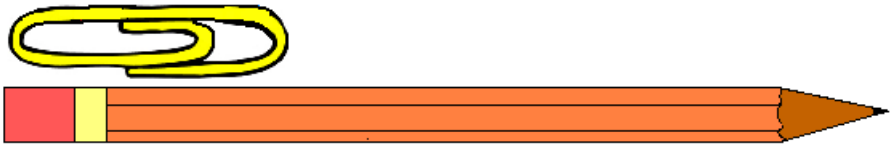

About how many paper clips long is the pencil?

A. about 2 paper clips **B.** about 3 paper clips **C.** about 6 paper clips **D.** about 12 paper clips

5.

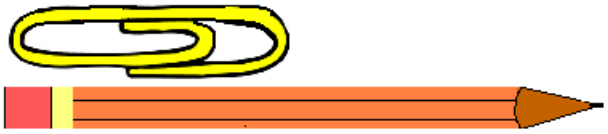

About how many paper clips long is the pencil?

A. about 2 paper clips **B.** about 3 paper clips **C.** about 6 paper clips **D.** about 12 paper clips

6.

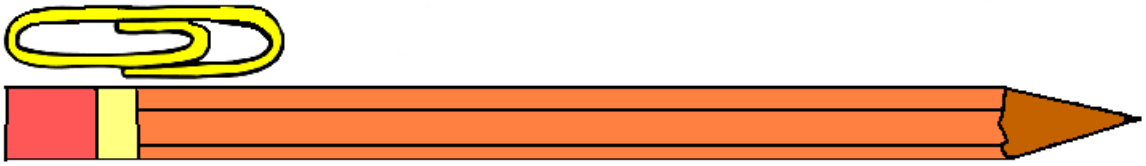

About how many paper clips long is the pencil?

A. about 2 paper clips **B.** about 4 paper clips **C.** about 8 paper clips **D.** about 12 paper clips

Copyright © FreeMathProgram.com All rights reserved.

Measurement

Skill 3 - 21B

Length in Nonstandard Units

Directions: Use real objects. Measure each object using the nonstandard unit of measure written below.

7.

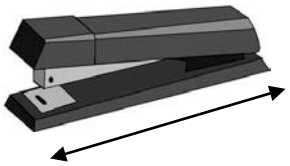

about _____ paper clips

8.

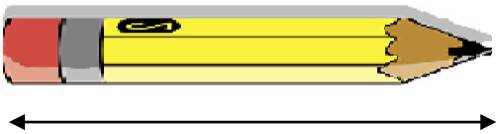

about _____ paper clips

9.

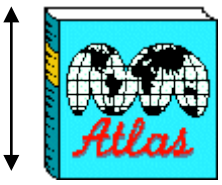

about _____ paper clips

10.

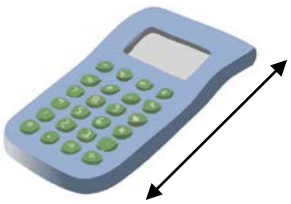

about _____ paper clips

11.

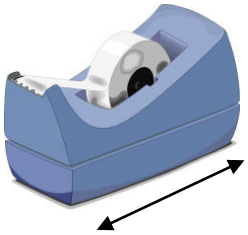

about _____ paper clips

12.

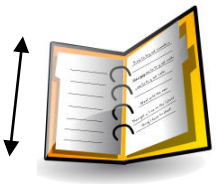

about _____ paper clips

Copyright © FreeMathProgram.com All rights reserved.

Answer Key
Skill 3 - 21B

Using nonstandard units of measurement to estimate length.

Answers vary depending on size of paper clip.

1. about 1 1/2 paper clips long **2.** about 4 paper clips long **3**. B

Page 2

4. B **5.** A **6.** B

Page 3

Answers will vary.

Copyright © FreeMathProgram.com All rights reserved.