

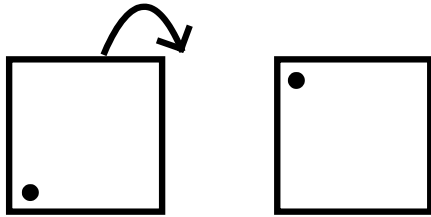
Geometry

Skill 3 - 24C

Understanding Slide, Flip, Turn

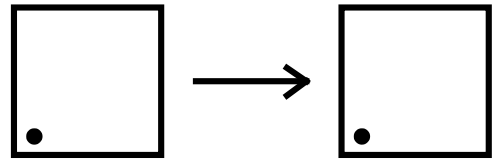
Directions: Look at the shape on the left. Now look at the shape on the right. Circle the answer that describes the move.

1.



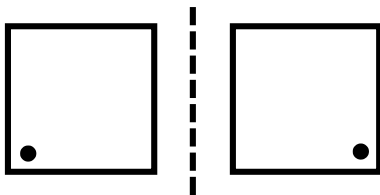
slide flip turn

2.



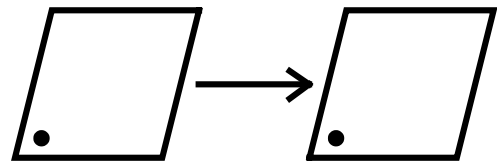
slide flip turn

3.



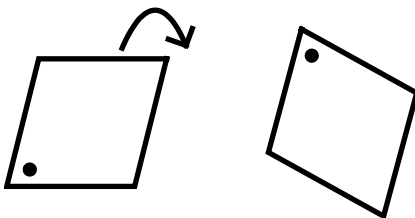
slide flip turn

4.



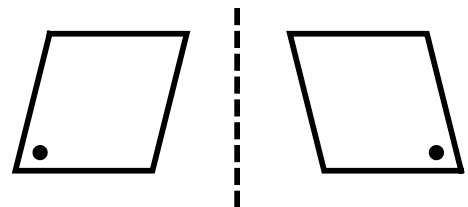
slide flip turn

5.



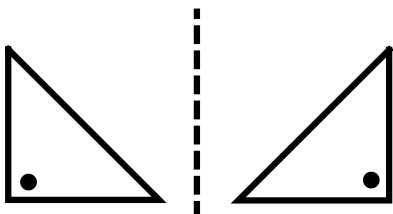
slide flip turn

6.



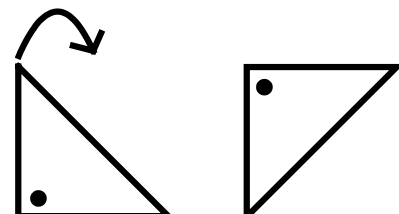
slide flip turn

7.



slide flip turn

8.



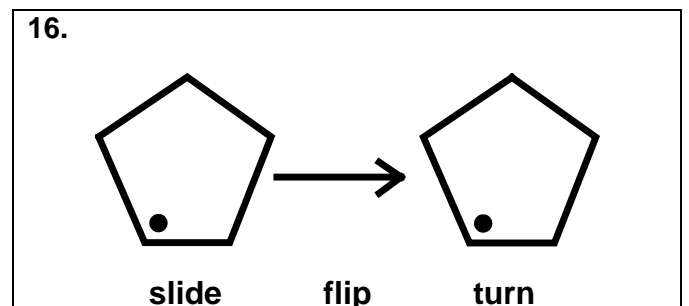
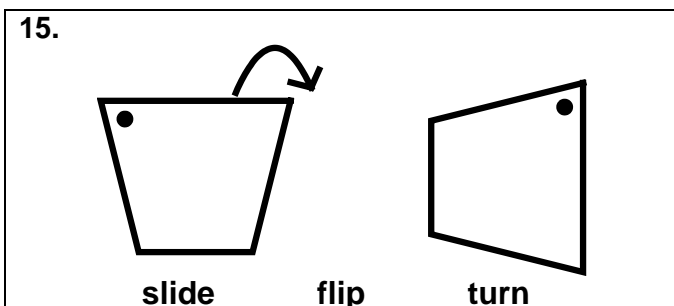
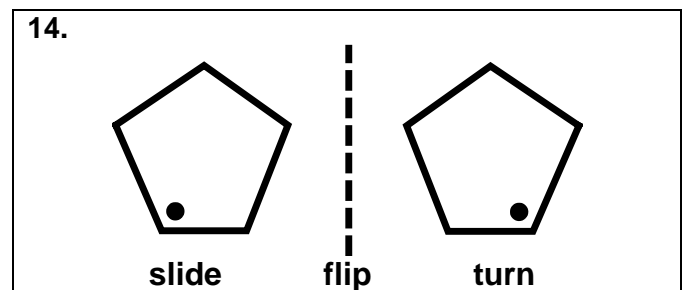
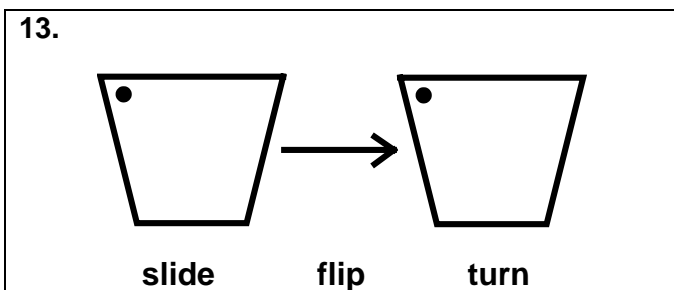
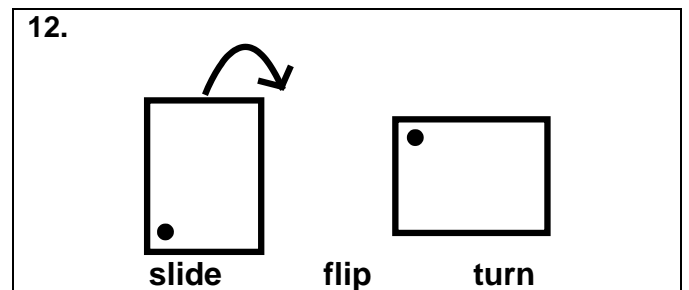
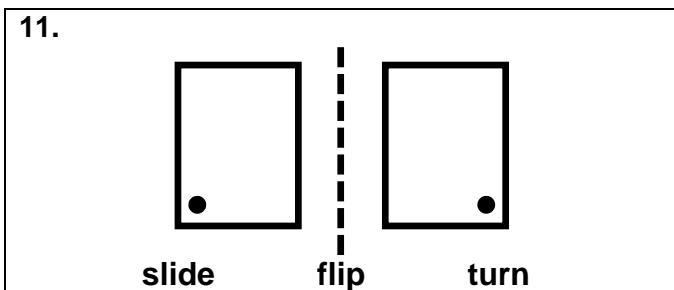
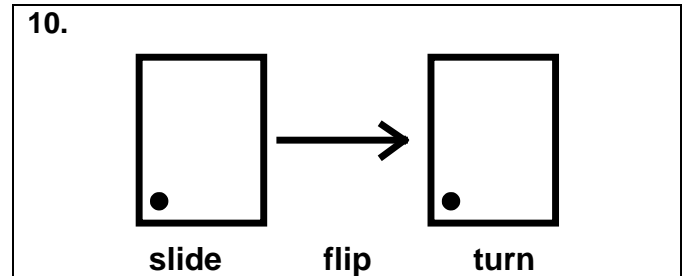
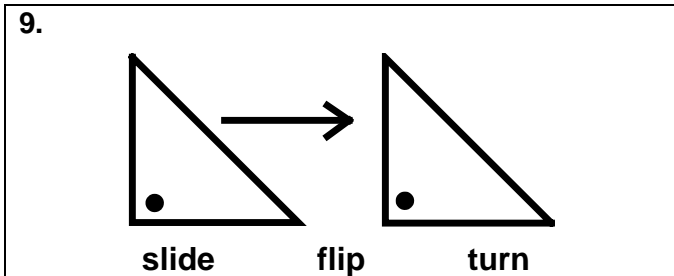
slide flip turn

Geometry

Skill 3 - 24C

Understanding Slide, Flip, Turn

Directions: Look at the shape on the left. Now look at the shape on the right. Circle the answer that describes the move.



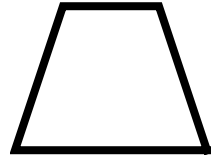
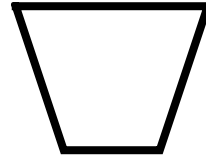
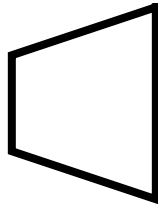
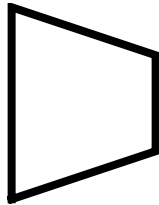

Geometry

Skill 3 - 24C


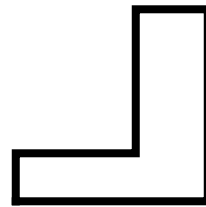
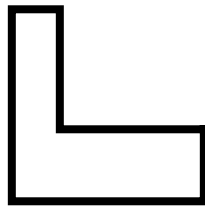

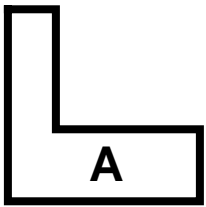
Understanding Slide, Flip, Turn

Directions: Circle the figure that shows figure A turned 180°.


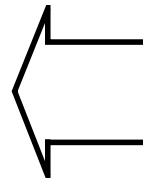


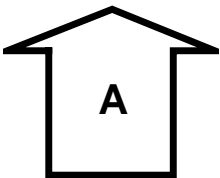
17.





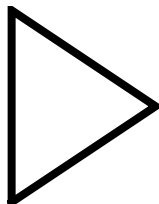
18.



19.



20.



Answer Key
Skill 3 - 24C

1.	slide	flip	turn
3.	slide	flip	turn
5.	slide	flip	turn
7.	slide	flip	turn
9.	slide	flip	turn
11.	slide	flip	turn
13.	slide	flip	turn
15.	slide	flip	turn

2.	slide	flip	turn
4.	slide	flip	turn
6.	slide	flip	turn
8.	slide	flip	turn
10.	slide	flip	turn
12.	slide	flip	turn
14.	slide	flip	turn
16.	slide	flip	turn

