Name _____ Date _____

Geometry

Skill 3 - 24D

Symmetry

Directions: Follow the directions for each figure. The first one is done for you.

1.

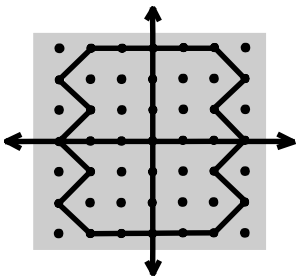

EXAMPLE

Draw 2 lines of symmetry on this figure.

2.

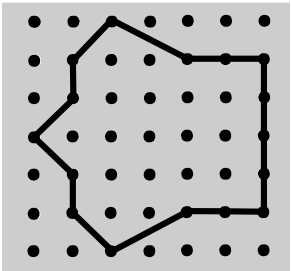

Draw 1 line of symmetry on this figure.

3.

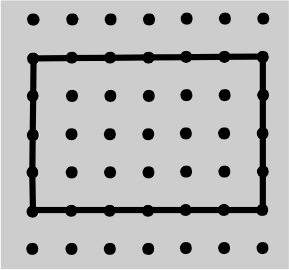

Draw 2 lines of symmetry on this figure.

4.

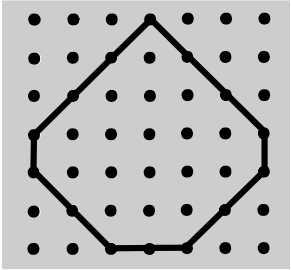

Draw 1 line of symmetry on this figure.

5.

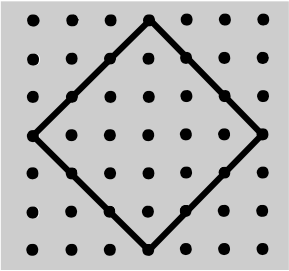

Draw 2 lines of symmetry on this figure.

6.

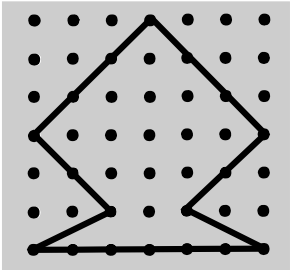

Draw 1 line of symmetry on this figure.

7.

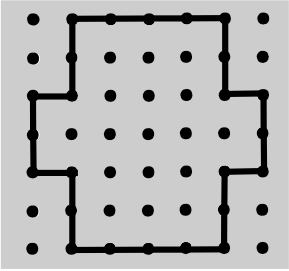

Draw 2 lines of symmetry on this figure.

8.

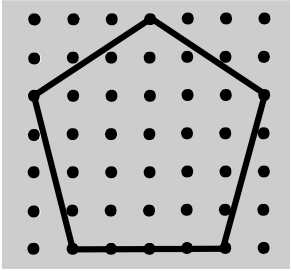

Draw 1 line of symmetry on this figure.

Copyright © FreeMathProgram.com All rights reserved.

Geometry

Skill 3 - 24D

Symmetry

Directions: Circle “yes” if the line drawn on the figure is a line of symmetry. Circle “no” if the line is not a line of symmetry.

9.

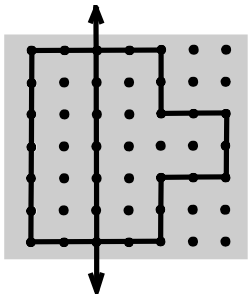

yes no

10.

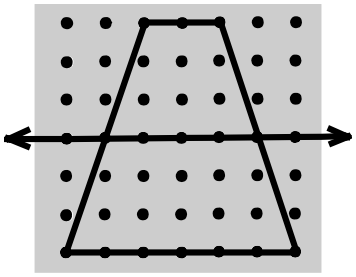

yes no

11.

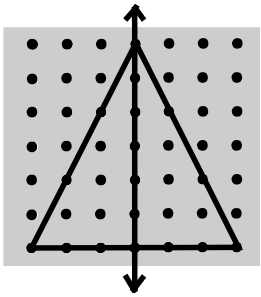

yes no

12.

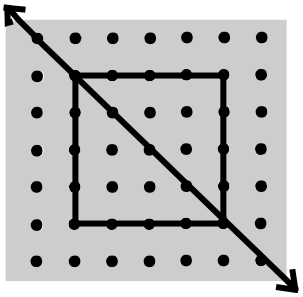

yes no

13.

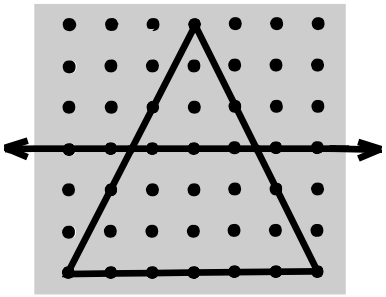

yes no

14.

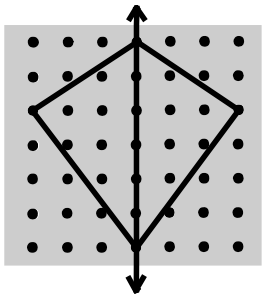

yes no

15.

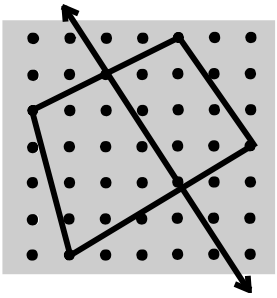

yes no

16.

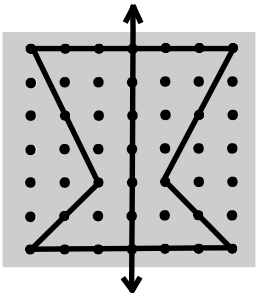

yes no

Copyright © FreeMathProgram.com All rights reserved.

Answer Key
Skill 3 - 24D

1.

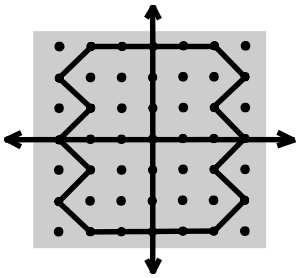

EXAMPLE

Draw 2 lines of symmetry on this figure.

2.

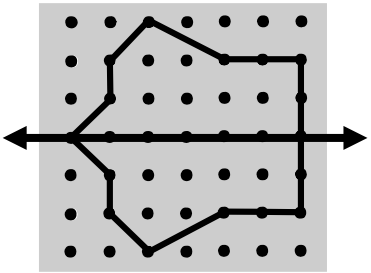

Draw 1 line of symmetry on this figure.

3.

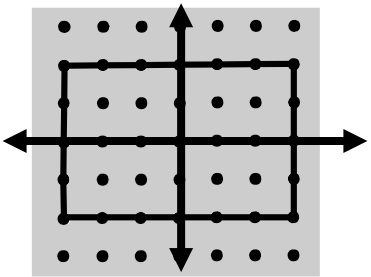

Draw 2 lines of symmetry on this figure.

4.

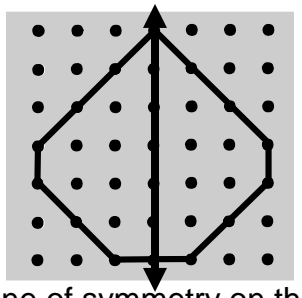

Draw 1 line of symmetry on this figure.

5.

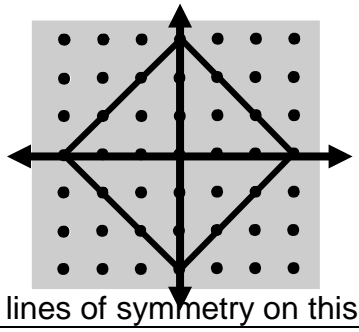

Draw 2 lines of symmetry on this figure.

6.

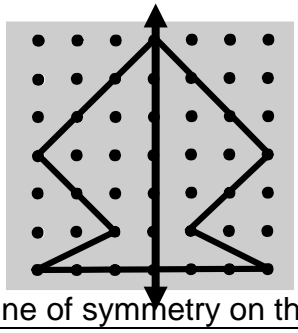

Draw 1 line of symmetry on this figure.

7.

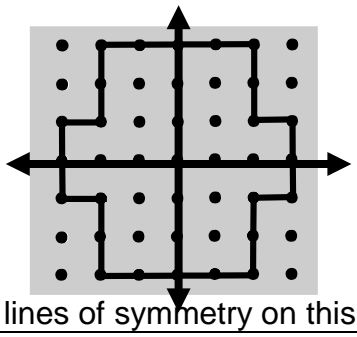

Draw 2 lines of symmetry on this figure.

8.

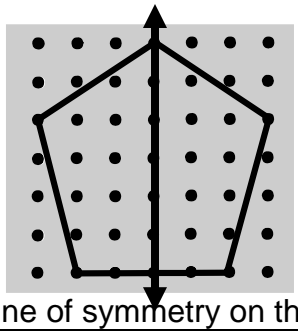

Draw 1 line of symmetry on this figure.

9.
yes **no**

10.
yes **no**

11.
yes no

12.
yes no

13.
yes **no**

14.
yes no

15.
yes **no**

16.
yes no

Copyright © FreeMathProgram.com All rights reserved.