Place Value

Skill 4 - 1G

Benchmark Numbers

Example

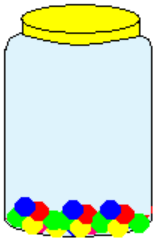

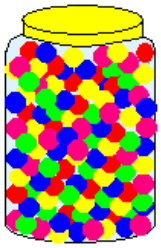

This jar has 20 gumballs. **Use the number 20 as a** benchmark **to estimate the number in the next jar.**

About how many gumballs are in this jar?

Circle the most reasonable number

A. About 50 gumballs

B. About 200 gumballs

C. About 900 gumballs

1.

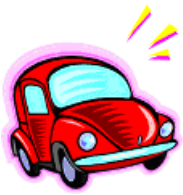

This car has 4 wheels.

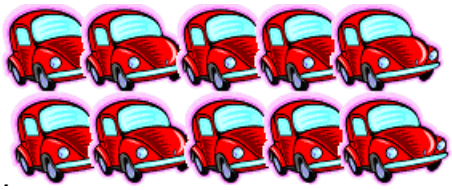

Use the **benchmark** to decide **about** how many wheels are on these cars in all?

Circle the most reasonable number

A. About 40 wheels

B. About 400 wheels

C. About 1,000 wheels

2.

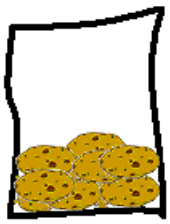

There are about 10 cookies in this bag.

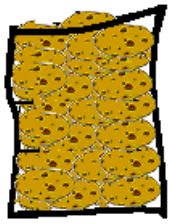

About how many cookies are in this bag?

Circle the most reasonable number

A. About 30 cookies

B. About 100 cookies

C. About 300 cookies

Copyright © FreeMathProgram.com All rights reserved.

Place Value

Skill 4 - 1G

Benchmark Numbers

Directions: Follow the directions for each problem.

3.

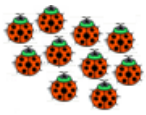

There are 10 ladybugs here.

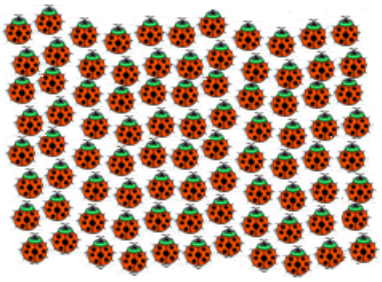

About how many ladybugs are here?

Circle the most reasonable number

A. About 20 ladybugs

B. About 100 ladybugs

C. About 500 ladybugs

4.

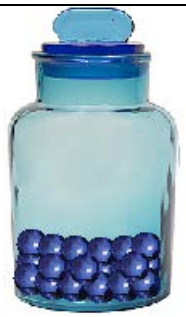

This jar has 50 gumballs.

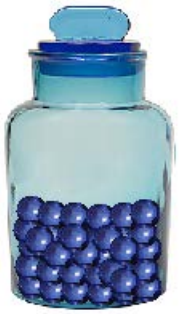

About how many gumballs are in this jar?

Circle the most reasonable number

A. About 50 gumballs

B. About 75 gumballs

C. About 200 gumballs

5.

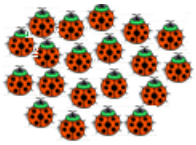

There are 20 ladybugs here.

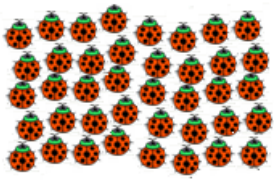

About how many ladybugs are here?

Circle the most reasonable number

A. About 40 ladybugs

B. About 100 ladybugs

C. About 200 ladybugs

Copyright © FreeMathProgram.com All rights reserved.

Place Value

Skill 4 - 1G

Benchmark Numbers

Directions: Follow the directions for each problem.

6.

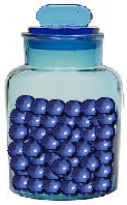

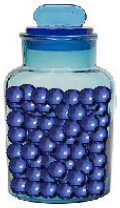

This jar has 150 gumballs. Use the number 150 as a **benchmark** to estimate the number in the next jar.

About how many gumballs are in this jar?

Circle the most reasonable number.

A. About 100 gumballs.

B. About 180 gumballs

C. About 250 gumballs

7.

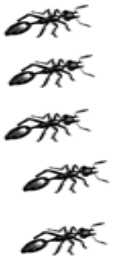

There are 5 ants here.

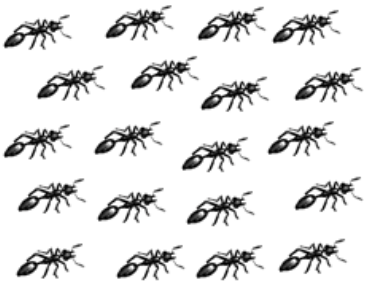

About how many ants are here?

Circle the most reasonable number

A. About 10 ants

B. About 20 ants

C. About 100 ants

8.

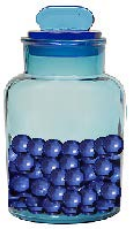

There are 20 gumballs here.

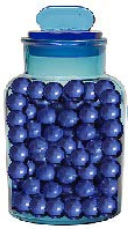

About how many gumballs are here?

Circle the most reasonable number

A. About 40 gumballs

B. About 80 gumballs

C. About 150 gumballs

Copyright © FreeMathProgram.com All rights reserved.

Answer Key
Skill 4 - 1G

Benchmark Numbers

Pg. 1

1. A. About 40 wheels

2. A. About 30 cookies

Pg. 2

3. B. About 100 ladybugs

4. B. About 75 gumballs

5. A. About 40 ladybugs

Pg. 3

6. B. About 180 gumballs

7. B. About 20 ants

8. A. About 40 gumballs