Analyze and Graph Data
Skill 5 - 8D

Test question 08D. Make a vertical bar graph.

Favorite Hobby	
Hobby	**Number**
Reading	40
Sewing	12
Pottery	35
Hiking	20
Knitting	5

1. Use the grid to make a vertical bar graph using the data in the table.

2. Write the title along the top of the grid.

3. Write a scale using the appropriate interval along the vertical axis and label this section, "Number of Votes".

ANSWER

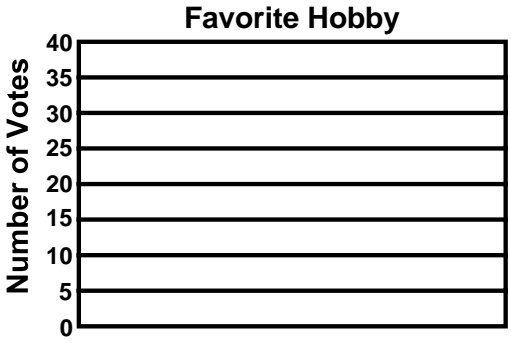

The data has a range from 5-40 so we use a scale of 0 - 40 The scale has an interval of 5 which is good for this set of data.

4. List each subject along the bottom of the graph (horizontal axis) and label this section, "Hobby".

5.

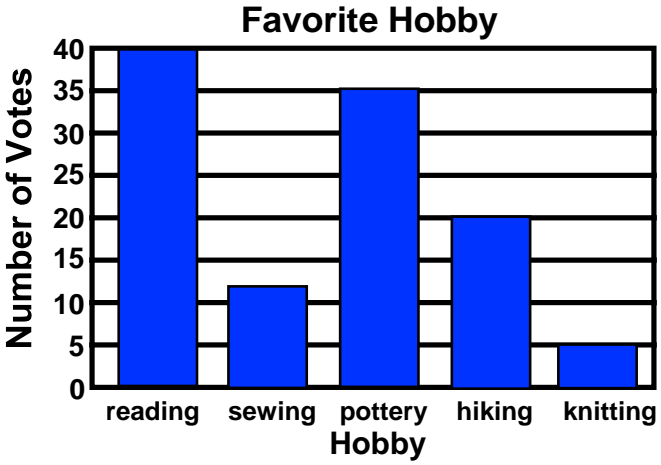

Use the data in the table to draw a vertical bar for each subject. Color each bar.

ANSWER

1.

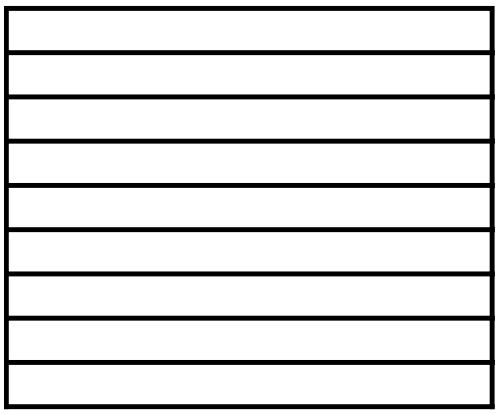

Use the data below to make a bar graph.

Points Scored	
Day	**Points**
Monday	30
Tuesday	90
Wednesday	25
Thursday	70
Friday	43

hint; The data has a range from 25 to 90 so use a scale of 0 – 90. Use an interval of 10.

Copyright © FreeMathProgram.com All rights reserved.

Analyze and Graph Data
Skill 5 - 8D

2.

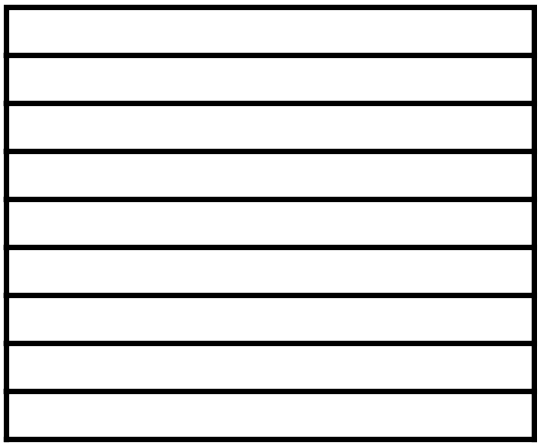

Use the data below to make a bar graph.

Book Sales	
Day	**Number Sold**
Monday	14
Tuesday	5
Wednesday	16
Thursday	12
Friday	6

3.

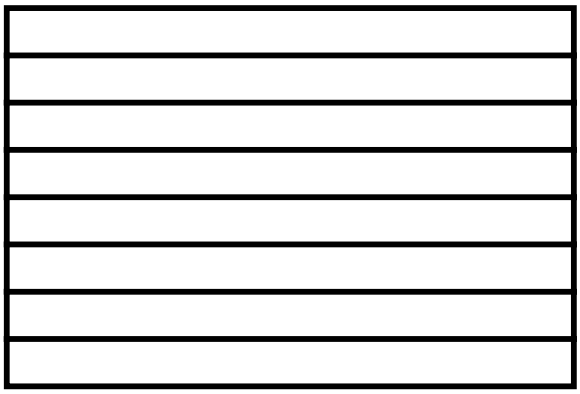

Use the data below to make a bar graph.

Laps Swam	
Swimmer	**Laps**
Kayla	70
Joey	40
Serena	80
Vijay	55
Marissa	15

4.

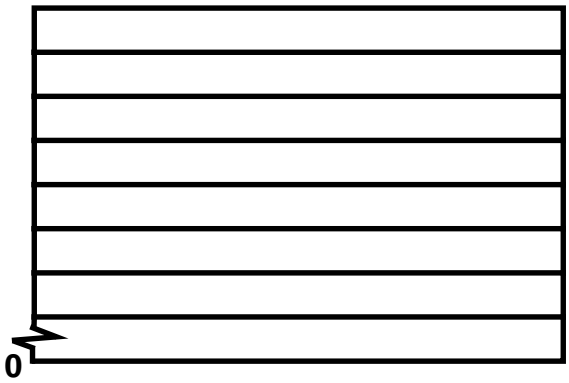

Use the data below to make a bar graph.

Distance Thrown	
Athlete	**Number of Feet**
Sean	63
Sandra	100
Pavil	40
Andrew	55
Alice	70

Copyright © FreeMathProgram.com All rights reserved.

Answers for grade 5 skill 08D

1.

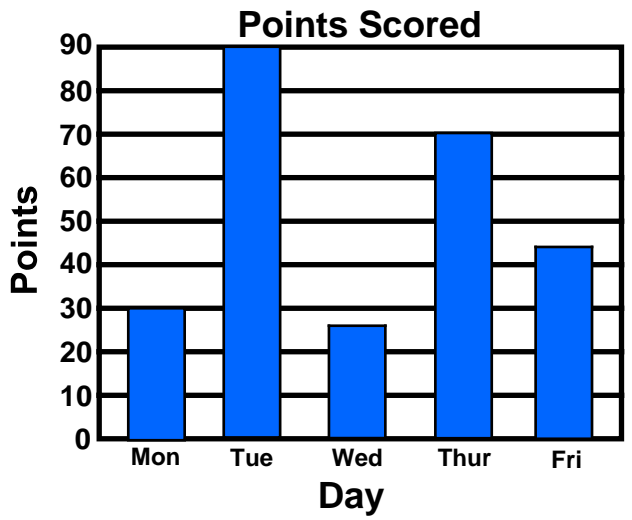

2.

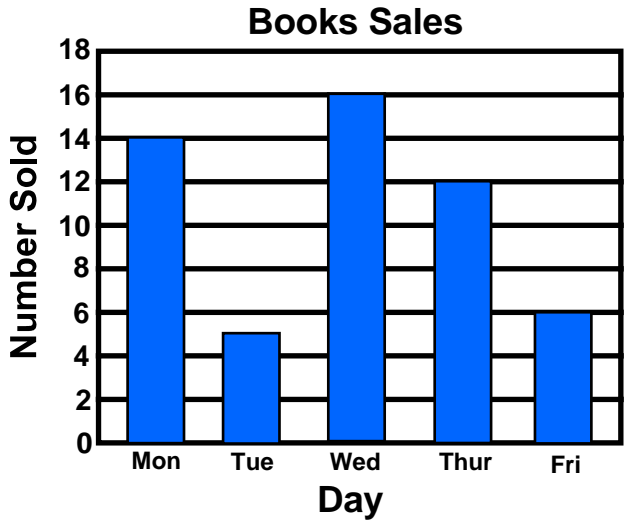

3.

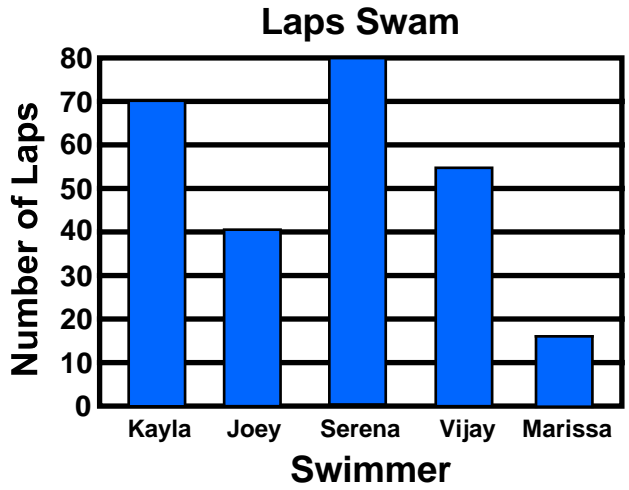

4.

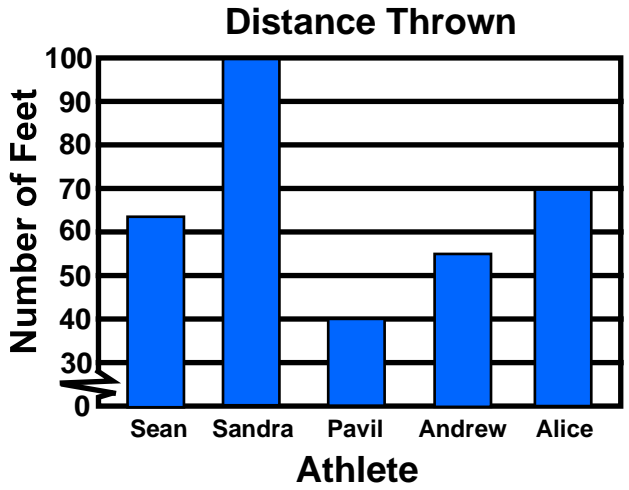

The break or jagged line between 0 and 30 shows that there is no data between 0 and 30.

Copyright © FreeMathProgram.com All rights reserved.