Name _____ Date _____

Skill 2 - 8E: Money

Use the Fewest Coins

Directions: Count the value of coins below. Write their total value on the line below the coins. Then, in the box on the right, draw coins that will show the same amount of money using the fewest number of coins. (Note to teacher: due to very low circulation of the half dollar we do not recommend that the student use it as part of the answer)

Example

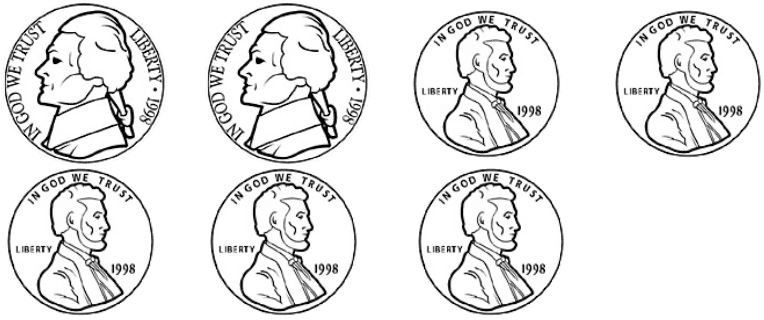

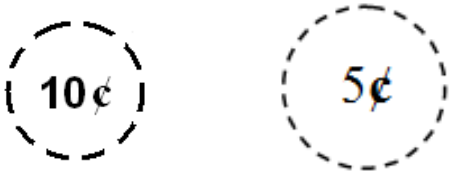

15 ¢

1.

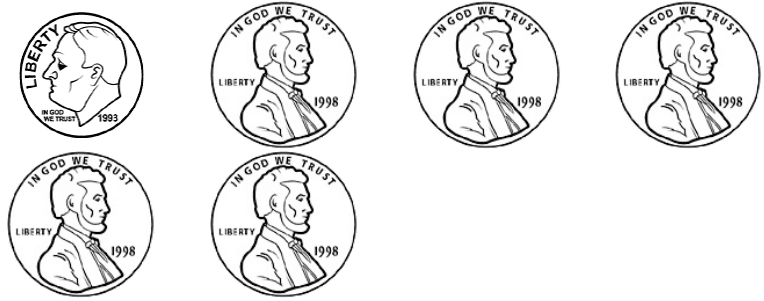

_____ ¢

2.

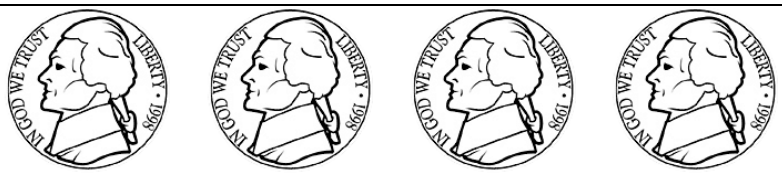

_____ ¢

Copyright © FreeMathProgram.com All rights reserved.

Name _____ Date _____

Skill 2 - 8E: Money

Use the Fewest Coins

Directions: Count the value of coins below. Write their total value on the line below the coins. Then, in the box on the right, draw coins that will show the same amount of money using the fewest number of coins.

3.

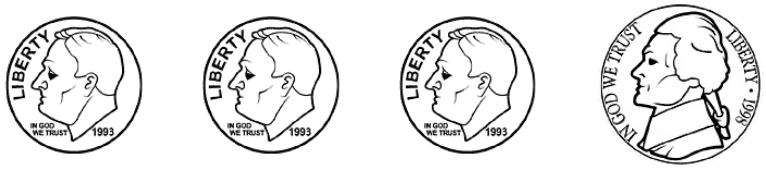

_____ ¢

4.

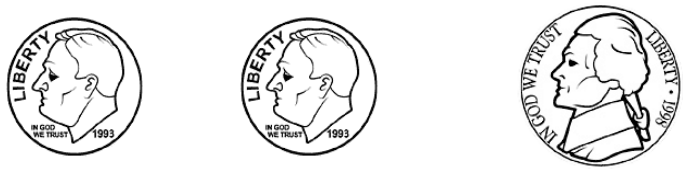

_____ ¢

5.

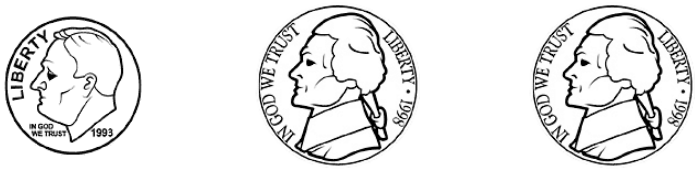

_____ ¢

Copyright © FreeMathProgram.com All rights reserved.

Name _____ Date _____

Skill 2 - 8E: Money

Use the Fewest Coins

Directions: Count the value of coins below. Write their total value on the line below the coins. Then, in the box on the right, draw coins that will show the same amount of money using the fewest number of coins.

6.

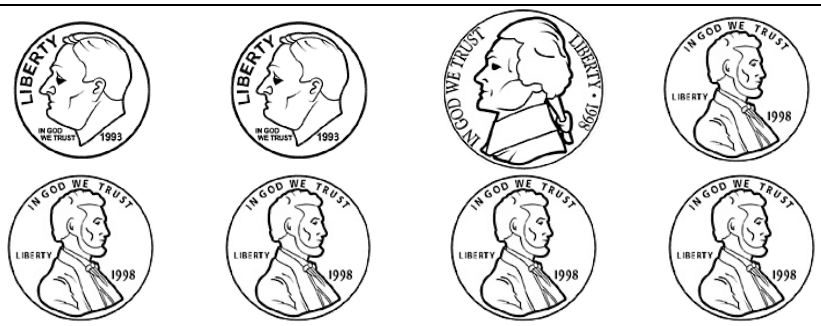

_____ ¢

7.

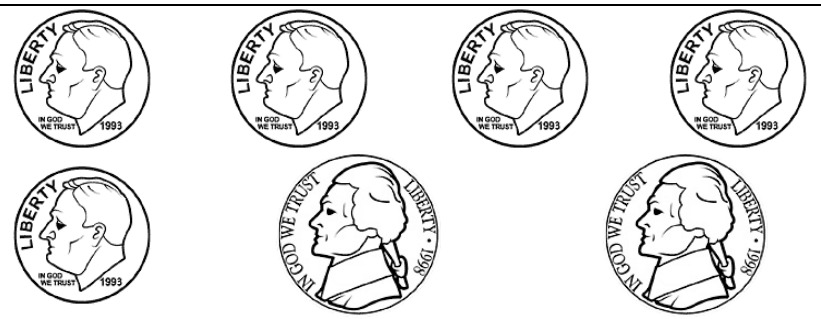

_____ ¢

8.

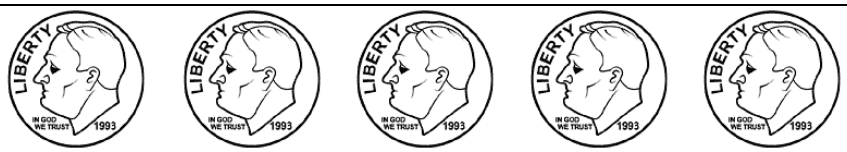

_____ ¢

Copyright © FreeMathProgram.com All rights reserved.

Name _____ Date _____

Skill 2 - 8E: Money

Use the Fewest Coins

Directions: Count the value of coins below. Write their total value on the line below the coins. Then, in the box on the right, draw coins that will show the same amount of money using the fewest number of coins.

9.

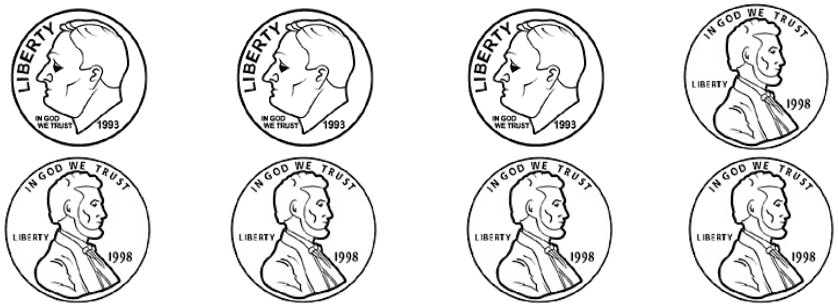

_____ ¢

10.

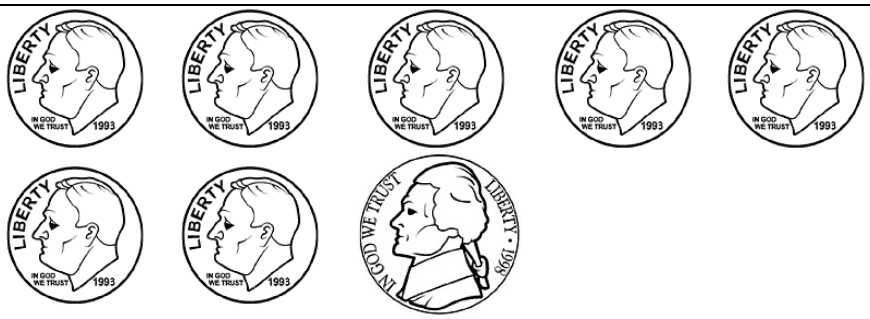

_____ ¢

11.

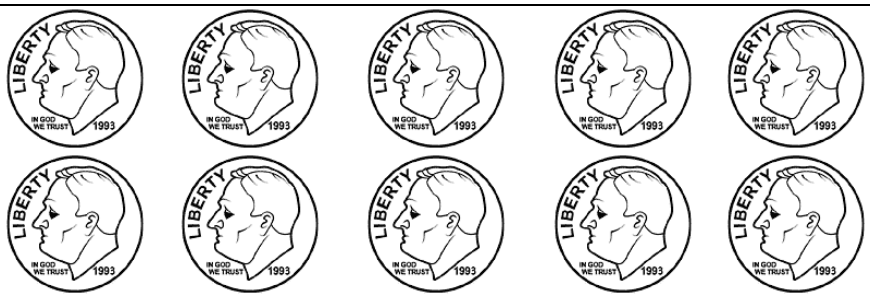

_____ ¢

Copyright © FreeMathProgram.com All rights reserved.

Name _____ Date _____

Skill 2 - 8E: Money

Use the Fewest Coins

Directions: Count the value of coins below. Write their total value on the line below the coins. Then, in the box on the right, draw coins that will show the same amount of money using the fewest number of coins.

12.

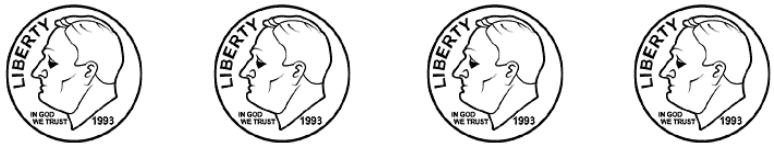

_____ ¢

13.

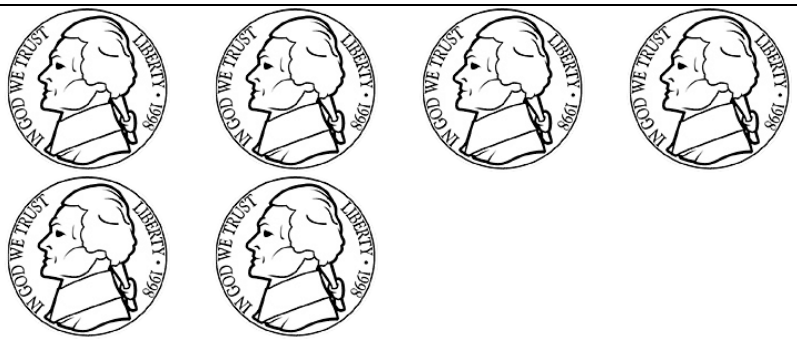

_____ ¢

14.

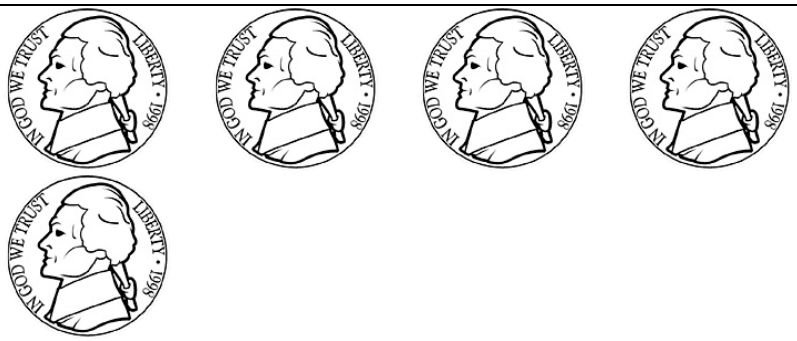

_____ ¢

Copyright © FreeMathProgram.com All rights reserved.

Answer Key
Skill 2 - 8E

Page 1

1. 1 dime and 1 nickel **2.** 2 dimes

Page 2

3. 1 quarter and 1 dime **4.** 1 quarter **5.** 2 dimes

Page 3

6. 1 quarter and 1 nickel **7.** 2 quarters and 1 dime **8.** 2 quarters

Page 4

9. 1 quarter and 1 dime **10.** 3 quarters **11.** 4 quarters

Page 5

12. 1 quarter, 1 dime and 1 nickel **13.** 1 quarter and 1 nickel **14.** 1 quarter