Name _____ Date _____

Skill 2 -18D: Measurement

Capacity: Cups, Pints, Quarts

Directions: Circle the container or group of containers that hold more.

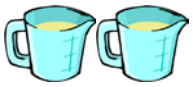

2 cups = 1 pint

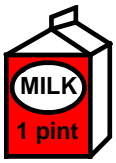

1.

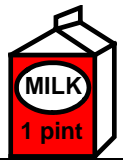

or

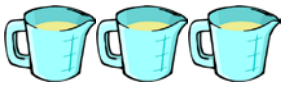

2.

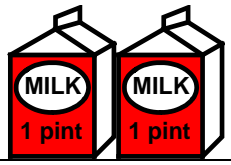

or

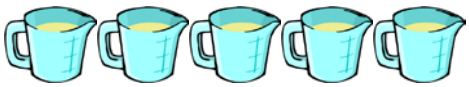

3.

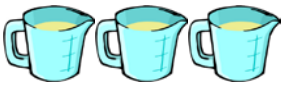

or

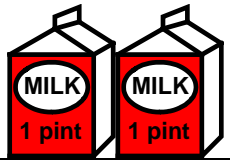

4.

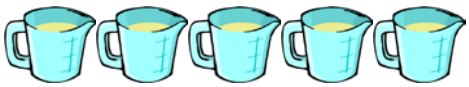

or

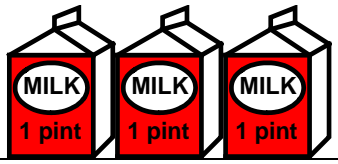

5.

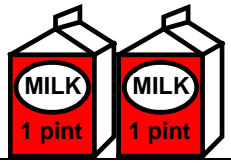

or

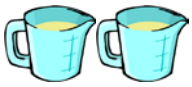

6.

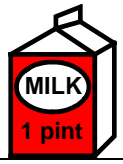

or

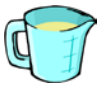

Copyright © FreeMathProgram.com All rights reserved.

Name _____ Date _____

Skill 2 -18D: Measurement

Capacity: Cups, Pints, Quarts

Directions: Circle the container or group of containers that hold more.

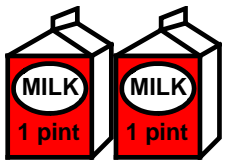

2 pints = 1 quart

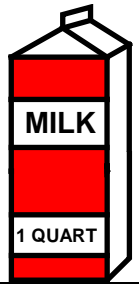

7.

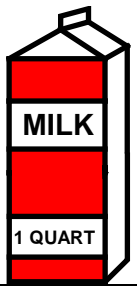

or

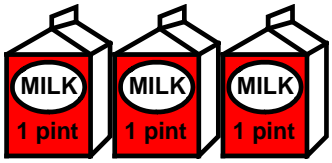

8.

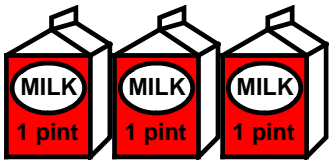

or

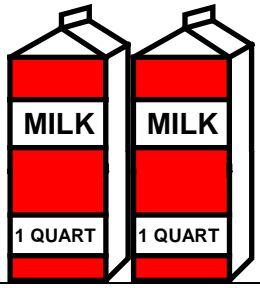

9.

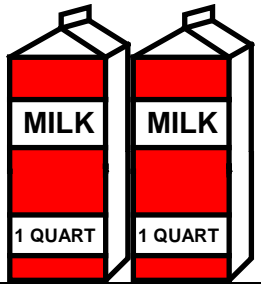

or

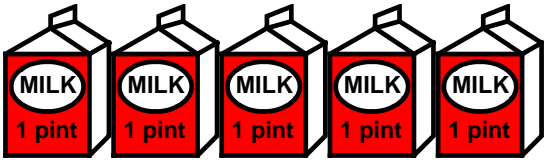

10.

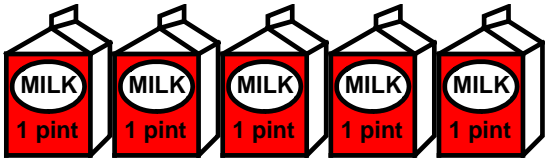

or

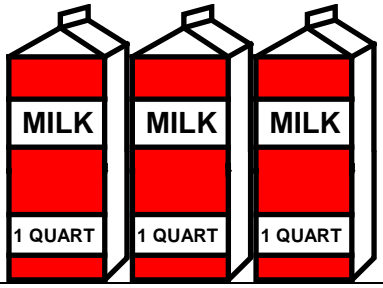

Copyright © FreeMathProgram.com All rights reserved.

Answer Key

Skill 2 -18D: Measurement

1.

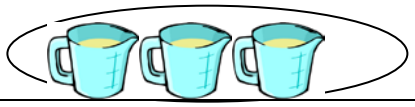

2.

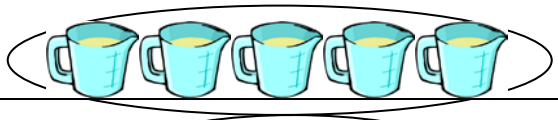

3.

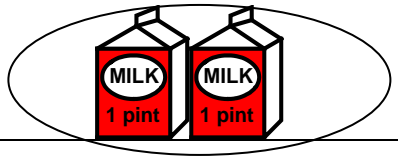

4.

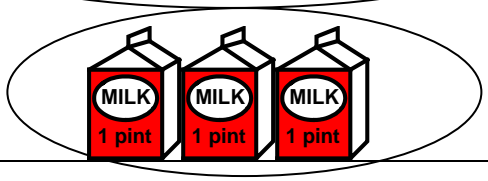

5.

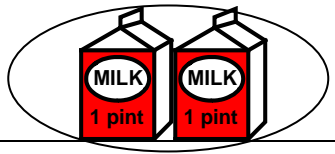

6.

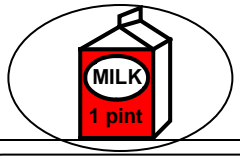

7.

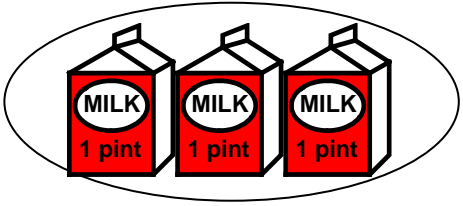

8.

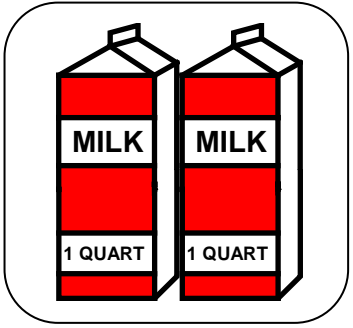

9.

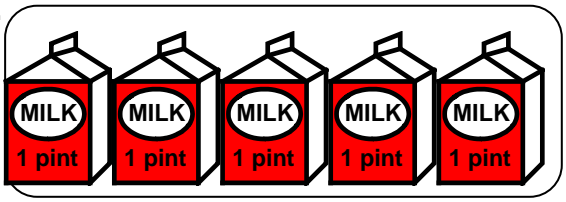

10.

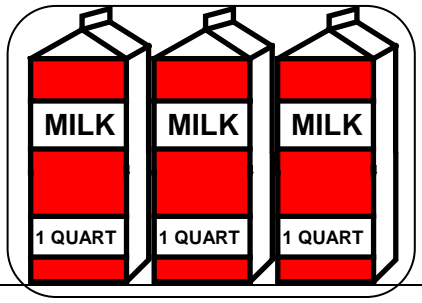

Copyright © FreeMathProgram.com All rights reserved.