Name _____ Date _____

Geometry

Skill 2 - 20E

Symmetry

FreeMathProgram.com

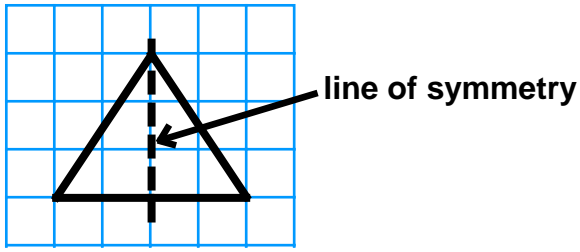

A line of symmetry shows two matching parts.

The dotted line is a line of symmetry. Both parts are exactly the same size and shape. If you fold the shape along the dotted line, both parts will match exactly.

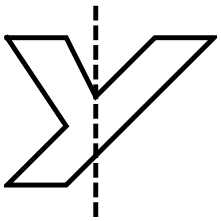

Does this shape have a line of symmetry?

The answer is no. If you fold this shape along the dotted line, the parts will not match.

Directions: Draw a line of symmetry on each shape.

1.

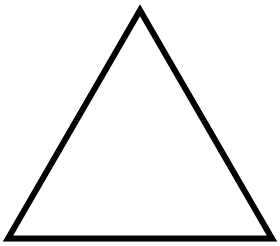

2.

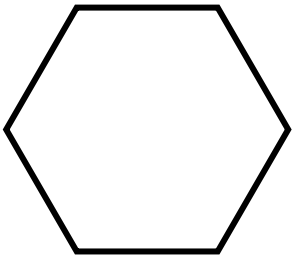

3.

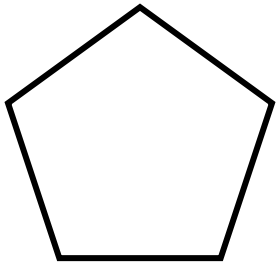

4.

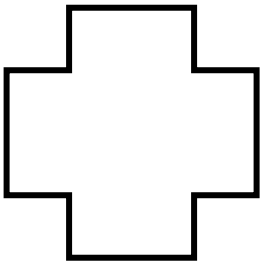

5.

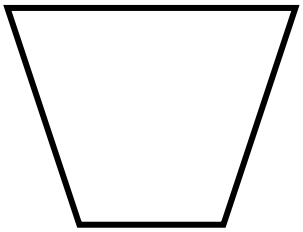

6.

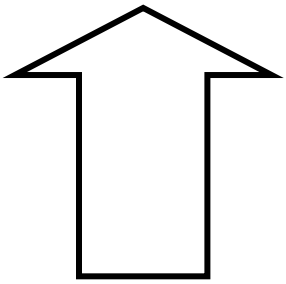

Copyright © FreeMathProgram.com All rights reserved.

Name _____ Date _____

Geometry

Skill 2 - 20E

FreeMathProgram.com

Symmetry

Directions: Draw a line of symmetry on each shape.

7.

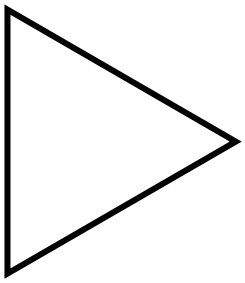

8.

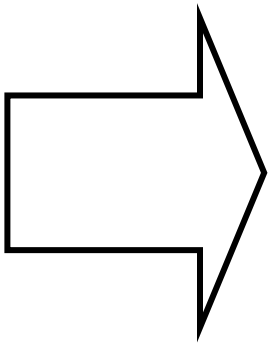

9.

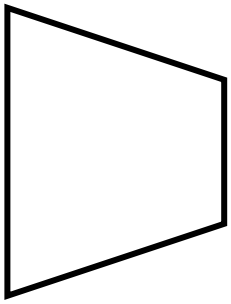

10.

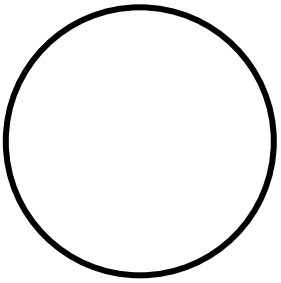

11.

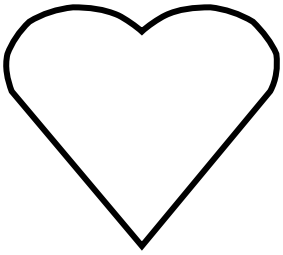

12.

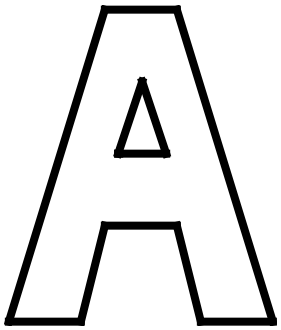

13.

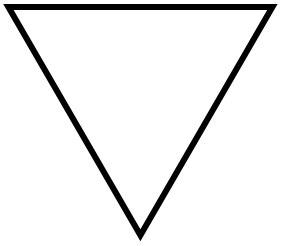

14.

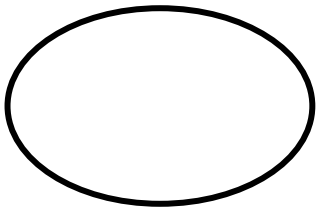

15.

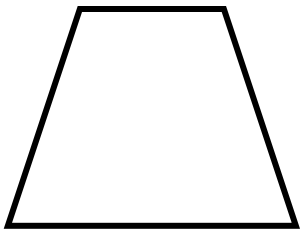

16.

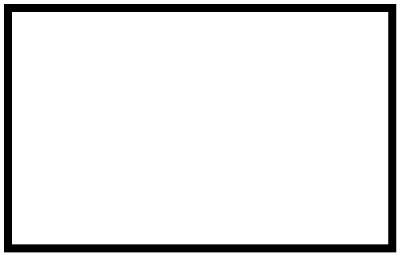

17.

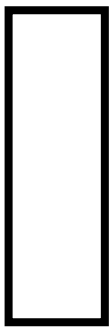

18.

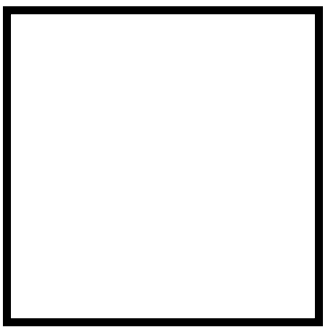

Copyright © FreeMathProgram.com All rights reserved.

Name _____ Date _____

Geometry
Skill 2 - 20E

FreeMathProgram.com

Symmetry

Directions: Draw a line of symmetry on each shape. Skip those shapes that do not have a line of symmetry.

19.

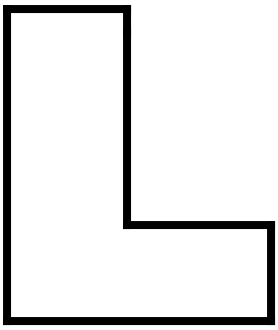

20.

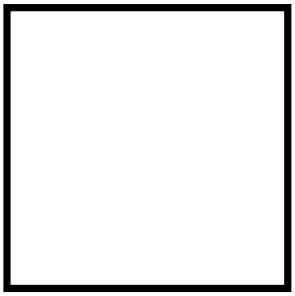

21.

M

22.

W

23.

7

24.

9

25.

3

26.

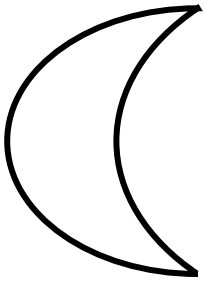

27.

R

28.

D

29.

B

30.

P

Name _____ Date _____

Geometry

Skill 2 - 20E

Symmetry

Directions: Draw the other half of each shape to show symmetry.

31.

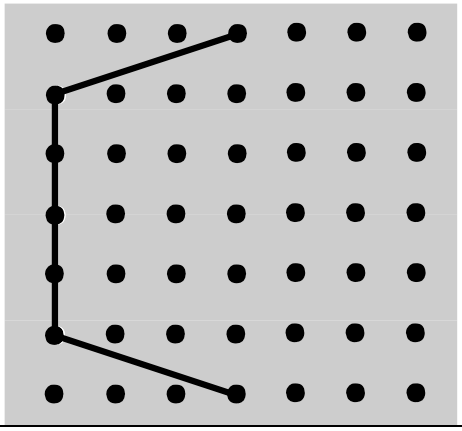

32.

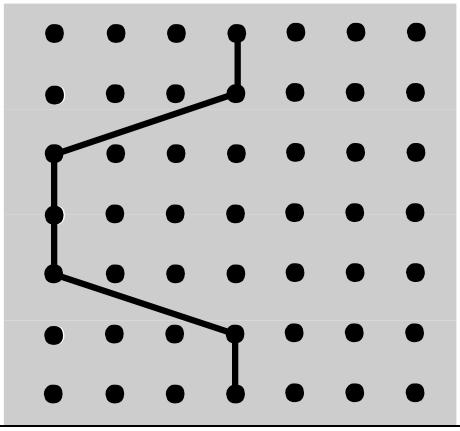

33.

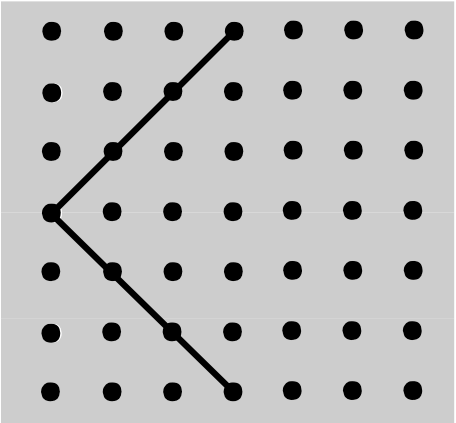

34.

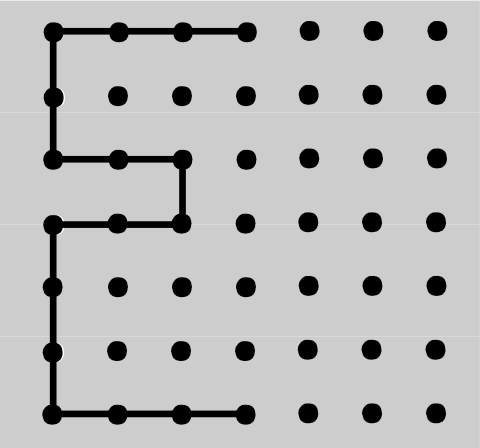

35.

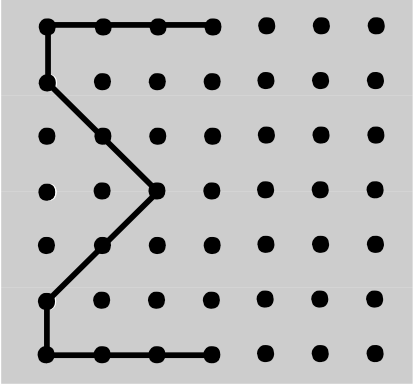

36.

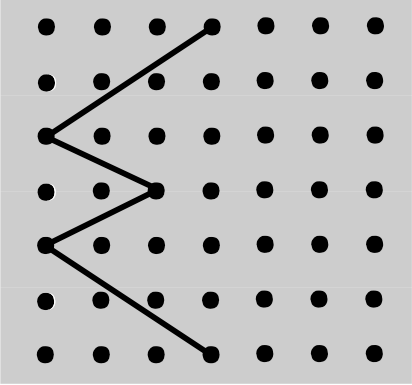

Copyright © FreeMathProgram.com All rights reserved.

Name _____ Date _____

Geometry

Skill 2 - 20E

Symmetry

Directions: Draw the other half of each shape to show symmetry.

37.

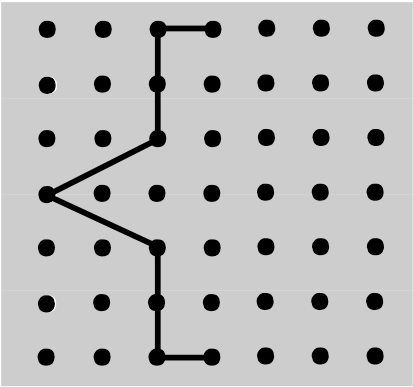

38.

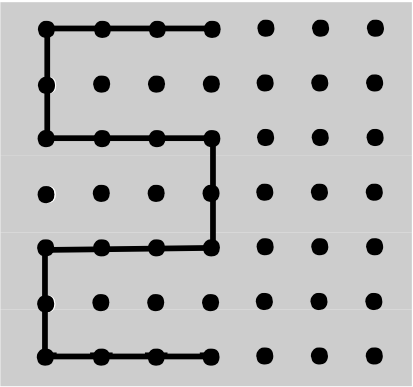

39.

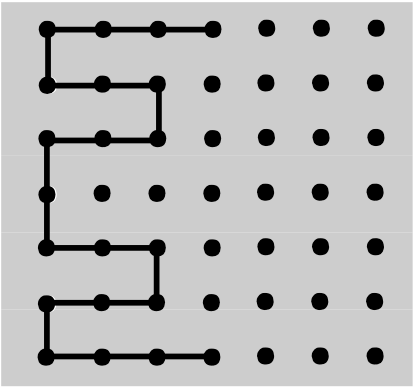

40.

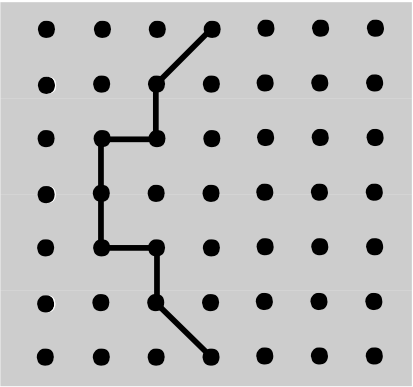

41.

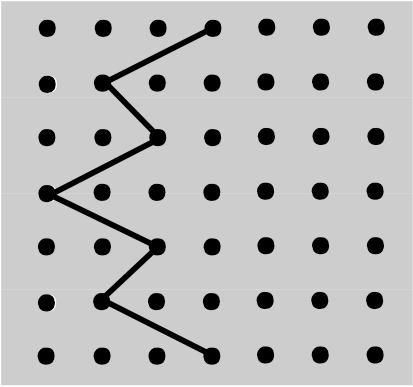

42.

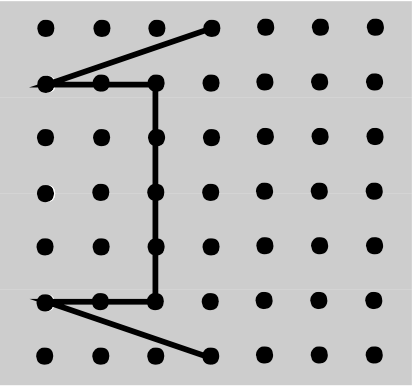

Copyright © FreeMathProgram.com All rights reserved.

Name _____ Date _____

Geometry

Skill 2 - 20E

Symmetry

Directions: Draw a line of symmetry.

43. 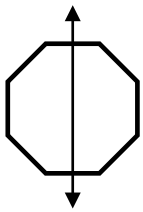	**44.** 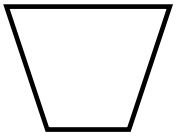	**45.** 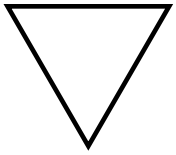
46.. 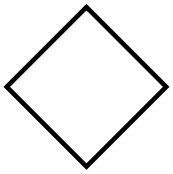	**47.** 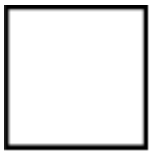	**48.** 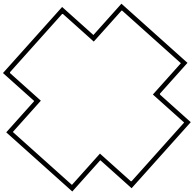
49. 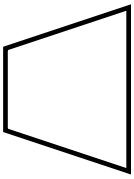	**50.** 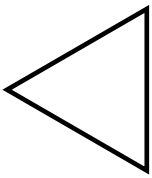	**51.** 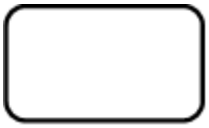
52. 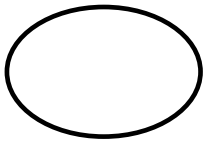	**53.** 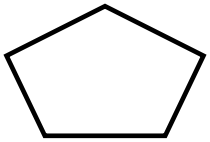	**54.** 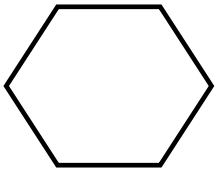
55. 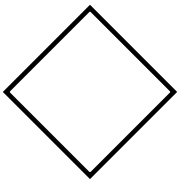	**56.** 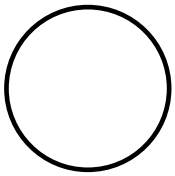	**57.** 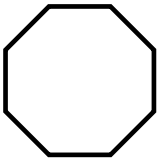

Copyright © FreeMathProgram.com All rights reserved.

Name _____ Date _____

Geometry

Skill 2 - 20E

Symmetry

Directions: Is the line a line of symmetry? Write yes or no..

58.

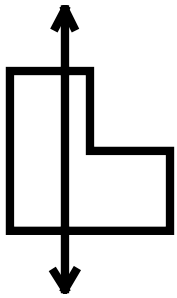

59.

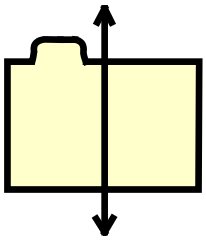

60.

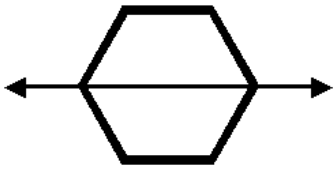

61.

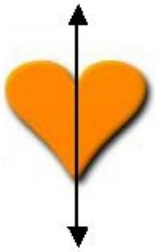

62.

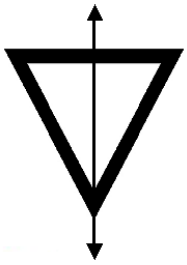

63.

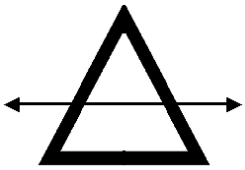

64..

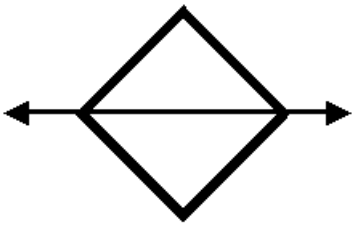

65.

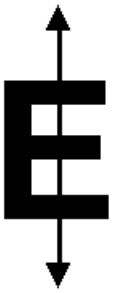

66.

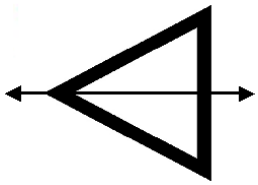

67.

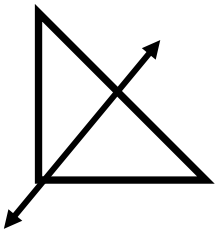

68.

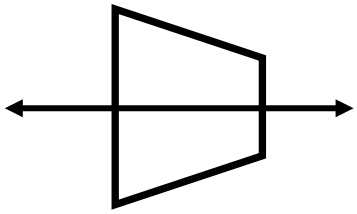

69.

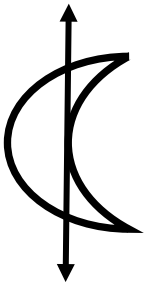

Copyright © FreeMathProgram.com All rights reserved.

Answer Key
Skill 2 - 20E

FreeMathProgram.com

Directions: Draw a line of symmetry each shape. Some shapes have more than one line of symmetry so not all of the answers are shown.

1.	**2.**	**3.**	**4.**	**5.**	**6.**

Page 2

7.	**8.**	**9.**	**10.**	**11.**	**12.**
13.	**14.**	**15.**	**16.**	**17.**	**18.**

Page 3

19.	**20.**	**21.**	**22.**	**23.**	**24.**
25.	**26.**	**27.**	**28.**	**29.**	**30.**

Copyright © FreeMathProgram.com All rights reserved.

Answer Key
Skill 2 - 20E
FreeMathProgram.com

Directions: Draw the other half of each shape to show symmetry.

31. 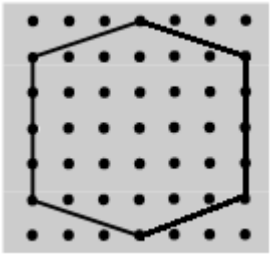	**32.** 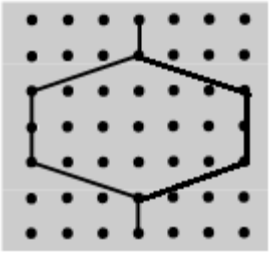	**33.** 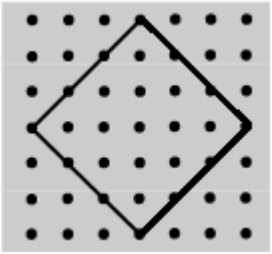	**34.** 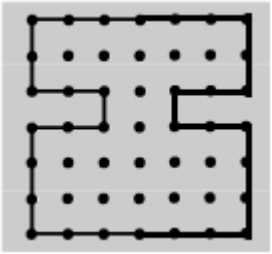
35. 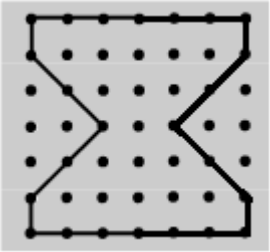	**36.** 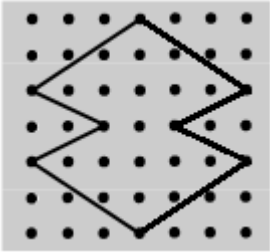	**37.** 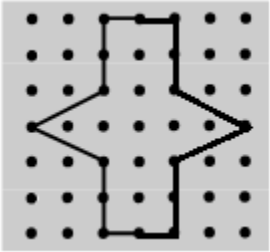	**38.** 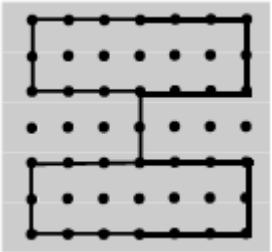
39. 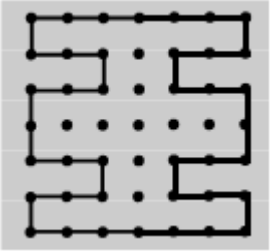	**40.** 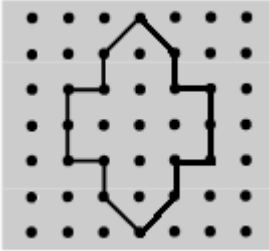	**41.** 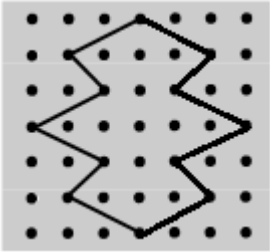	**42.** 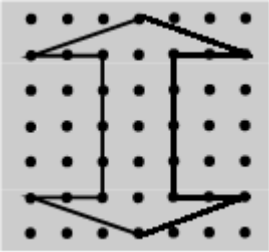

Page 6

43 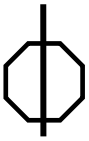	**44.** 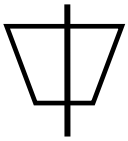	**45.** 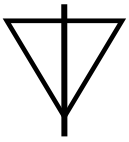
46. 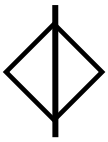	**47.** 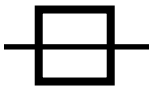	**48.** 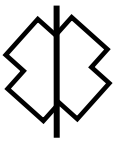

49. 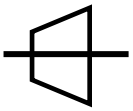	**50.** 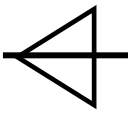	**51.** 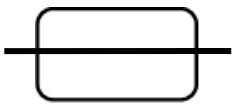

Copyright © FreeMathProgram.com All rights reserved.

Page 6 continued

52. 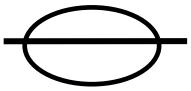	**53.** 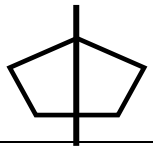	**54.** 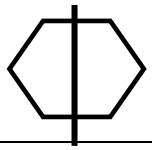
55. 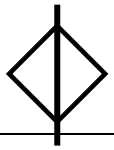	**56.** 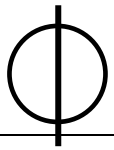	**57.** 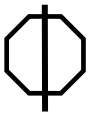

Page 7

58. No	**59.** No	**60.** Yes
61. Yes	**62.** Yes	**63.** No
64.. Yes	**65.** No	**66.** Yes
67. Yes	**68.** Yes	**69.** No

Copyright © FreeMathProgram.com All rights reserved.