Name _____ Date _____

Geometry

Skill 2 - 20F

FreeMathProgram.com

Understanding Slide, Flip, Turn

Shapes can be moved in different ways.

This move is a slide.	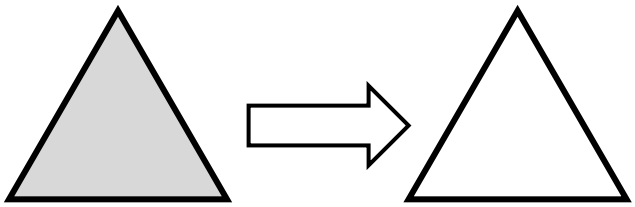
This move is a flip. (The dots help to see how the shape was moved)	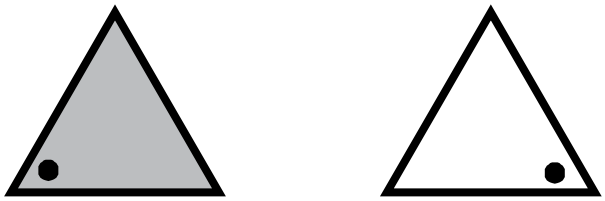
This move is a turn.	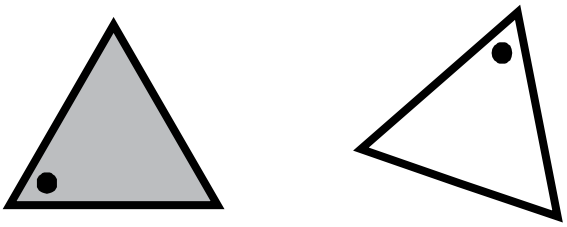

Begin Here

Directions: Look at the figure on the left. Now look at the figure on the right. Circle the answer that describes the move.

1. 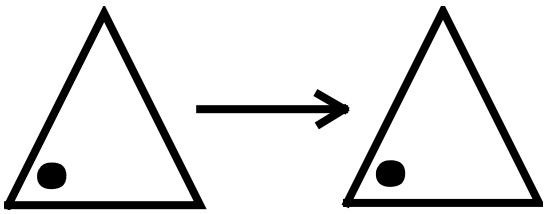 **slide flip turn**	**2.** 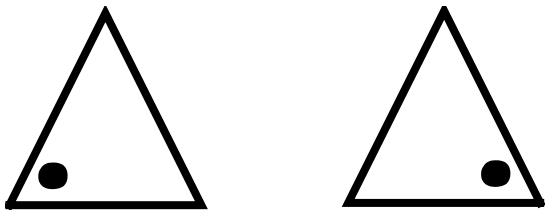 **slide flip turn**

Copyright © FreeMathProgram.com All rights reserved.

Name _____ Date _____

Geometry

Skill 2 - 20F

FreeMathProgram.com

Understanding Slide, Flip, Turn

3.

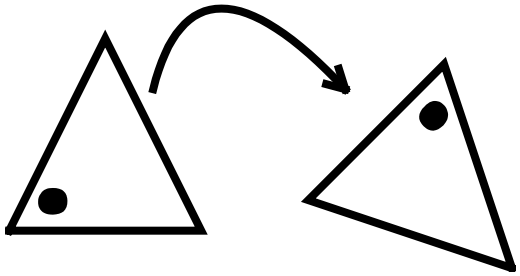

slide flip turn

4.

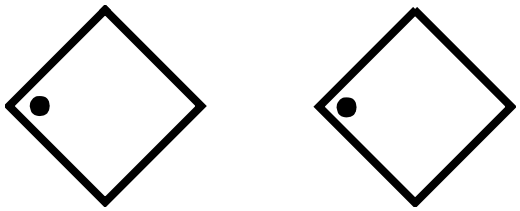

slide flip turn

5.

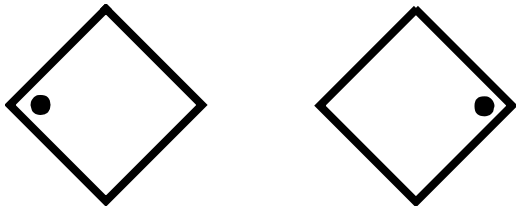

slide flip turn

6.

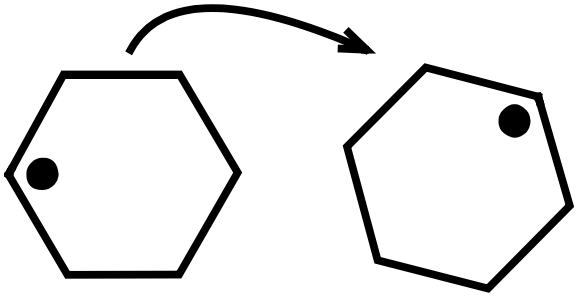

slide flip turn

7.

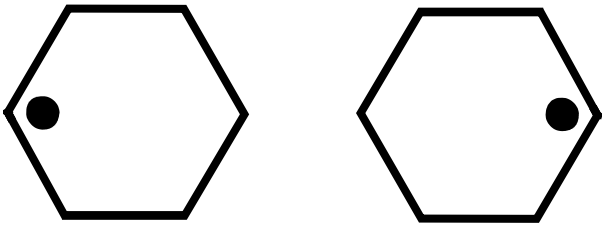

slide flip turn

8.

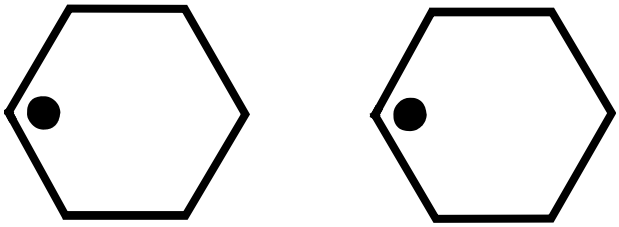

slide flip turn

9.

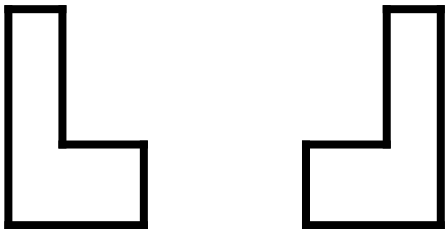

slide flip turn

10.

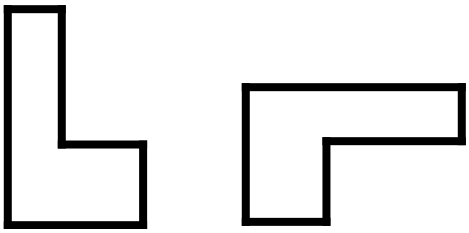

slide flip turn

Copyright © FreeMathProgram.com All rights reserved.

Name _____ Date _____

Geometry

Skill 2 - 20F

Understanding Slide, Flip, Turn

Directions: Look at the figure on the left. Now look at the figure on the right. Circle the answer that describes the move.

11.

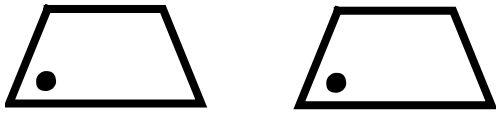

slide **flip** **turn**

12.

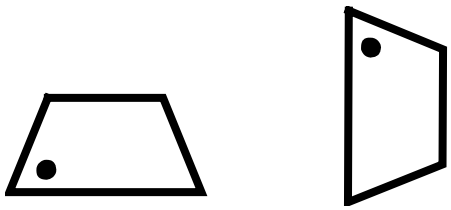

slide **flip** **turn**

13.

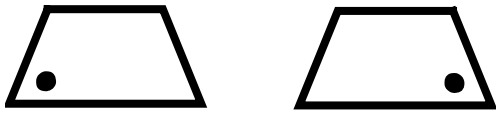

slide **flip** **turn**

14.

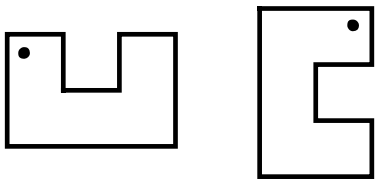

slide **flip** **turn**

15.

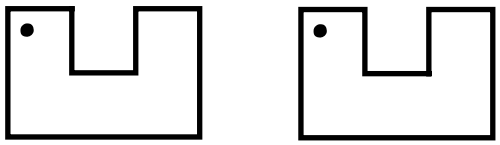

slide **flip** **turn**

16.

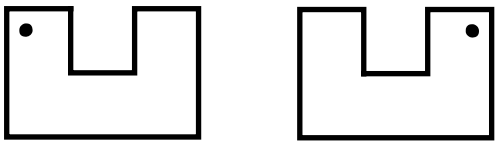

slide **flip** **turn**

17.

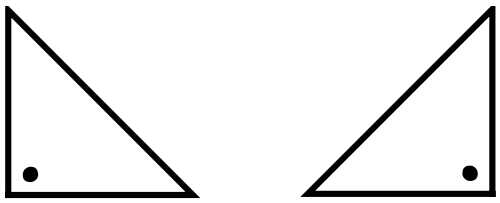

slide **flip** **turn**

18.

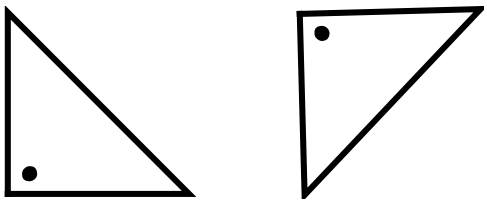

slide **flip** **turn**

Copyright © FreeMathProgram.com All rights reserved.

Name _____ Date _____

Geometry

Skill 2 - 20F

Understanding Slide, Flip, Turn

Directions: Look at the shape on the left. Now look at the shape on the right. Circle the answer that describes the move.

19.

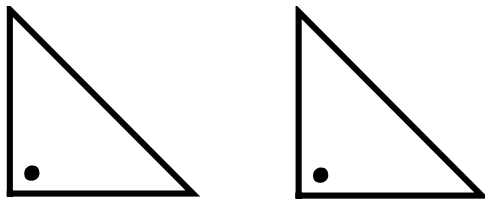

slide **flip** **turn**

20.

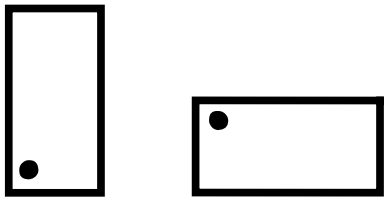

slide **flip** **turn**

21.

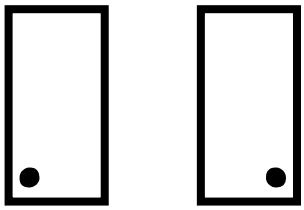

slide **flip** **turn**

22.

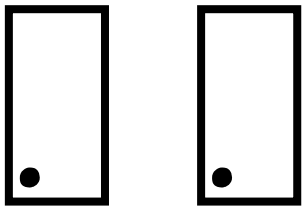

slide **flip** **turn**

23.

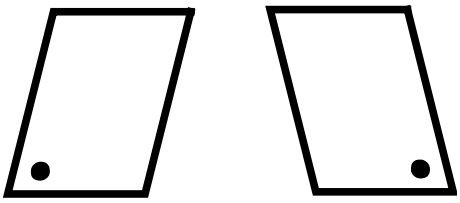

slide **flip** **turn**

24.

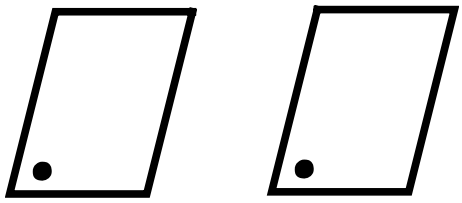

slide **flip** **turn**

25.

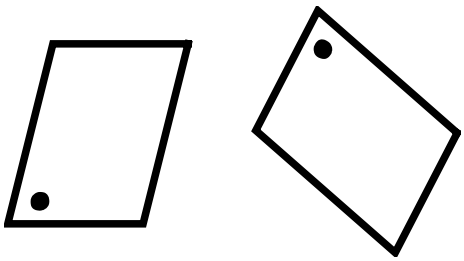

slide **flip** **turn**

26.

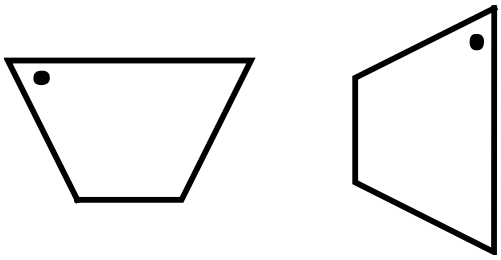

slide **flip** **turn**

Copyright © FreeMathProgram.com All rights reserved.

Answer Key
Skill 2 - 20F

FreeMathProgram.com

1. **slide** flip turn

2. slide **flip** turn

3. slide flip **turn**

4. **slide** flip turn

5. slide **flip** turn

6. slide flip **turn**

7. slide **flip** turn

8. **slide** flip turn

9. slide **flip** turn

10. slide flip **turn**

Page 2

11. **slide** flip turn

12. slide flip **turn**

13. slide **flip** turn

14. slide flip **turn**

15. **slide** flip turn

16. slide **flip** turn

17. slide **flip** turn

18. slide flip **turn**

Copyright © FreeMathProgram.com All rights reserved.

Answer Key
Skill 2 - 20F

FreeMathProgram.com

19.

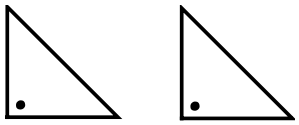

slide **flip** **turn**

20.

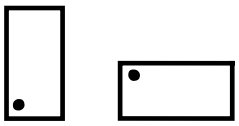

slide **flip** **turn**

21.

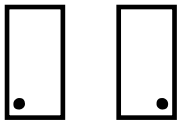

slide **flip** **turn**

22.

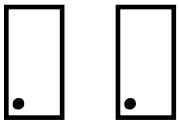

slide **flip** **turn**

23.

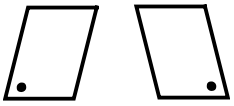

slide **flip** **turn**

24.

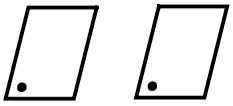

slide **flip** **turn**

25.

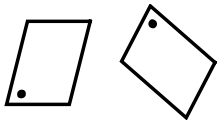

slide **flip** **turn**

26.

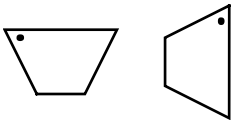

slide **flip** **turn**

Copyright © FreeMathProgram.com All rights reserved.