Name _____ Date _____

Fractions

Skill 2 - 25C

Thirds

Directions: Circle the shapes that have 3 equal parts.

1.

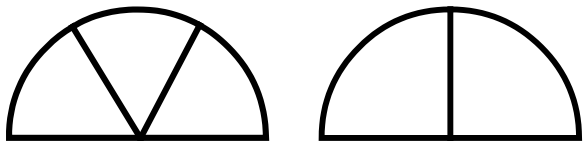

2.

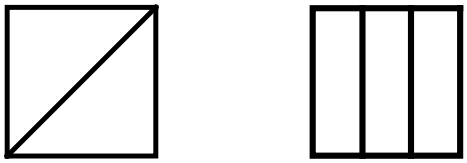

3.

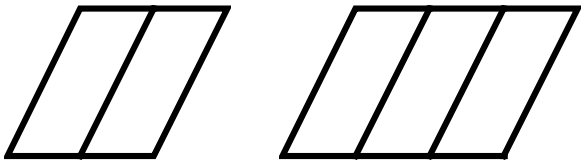

4.

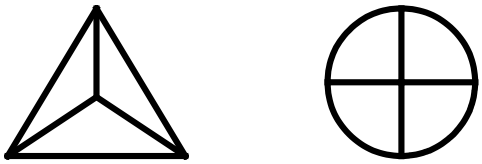

5.

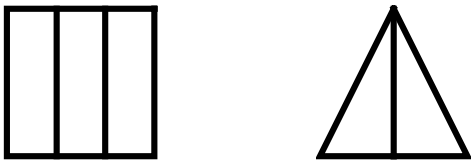

6.

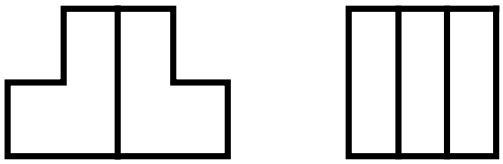

7.

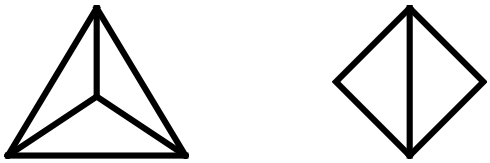

8.

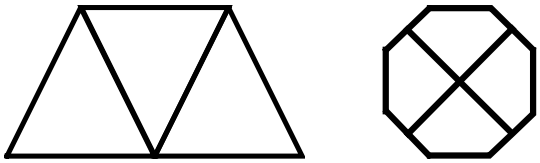

9.

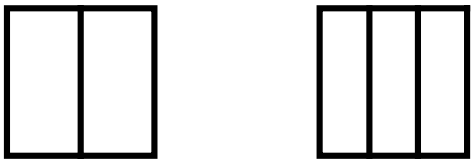

10.

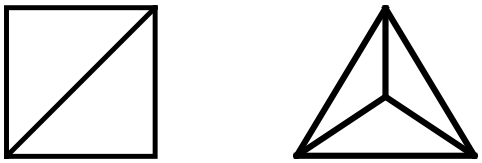

11.

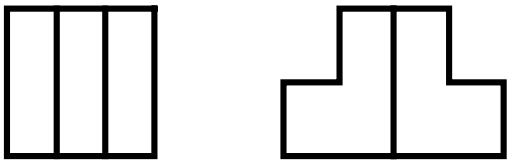

12.

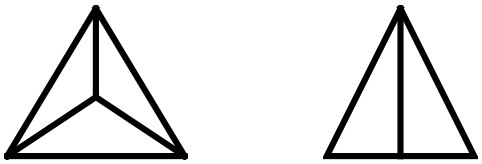

Copyright © FreeMathProgram.com All rights reserved.

Name _____ Date _____

Fractions

Skill 2 - 25C

Thirds

Directions: Circle the shapes that have 3 equal parts.

13.

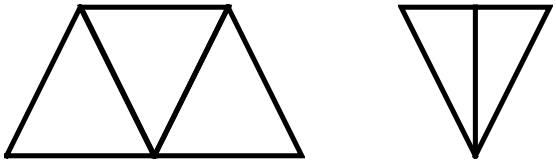

14.

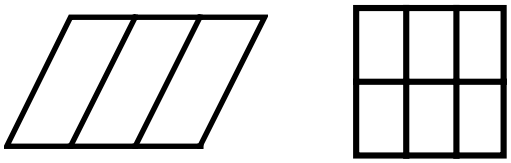

15.

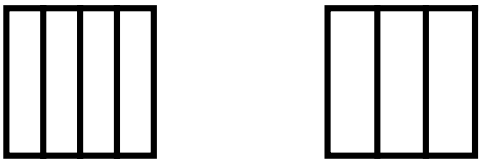

16.

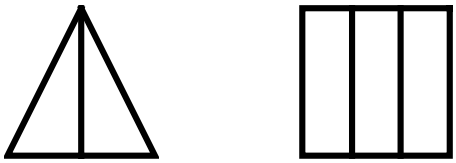

17.

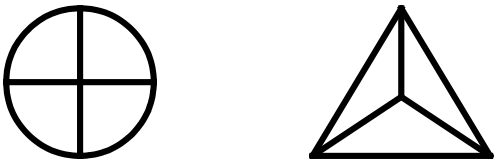

18.

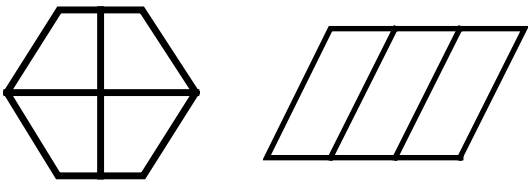

19.

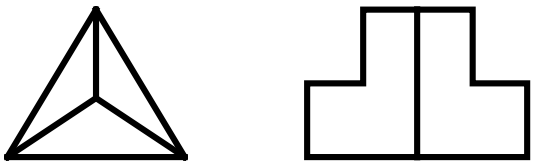

20.

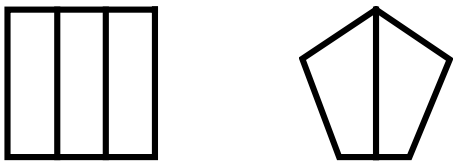

21.

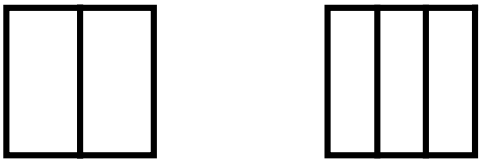

22.

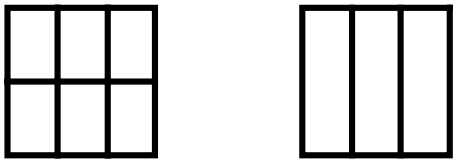

23.

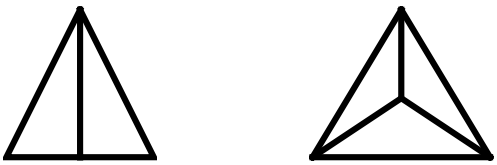

24.

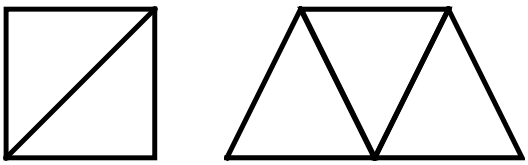

Copyright © FreeMathProgram.com All rights reserved.

Answer Key
Skill 2 - 25C

1.	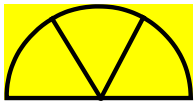	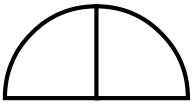	2.	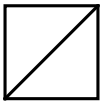	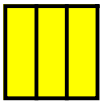
3.	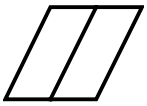	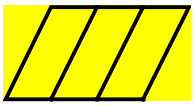	4.	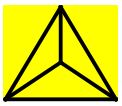	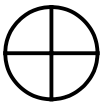
5.	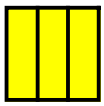	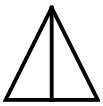	6.	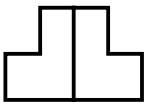	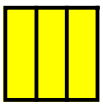
7.	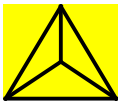	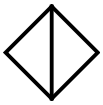	8.	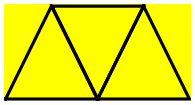	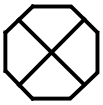
9.	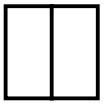	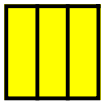	10.	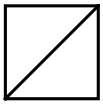	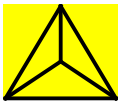
11.	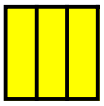	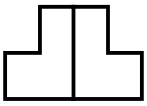	12.	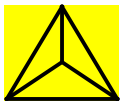	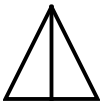
13.	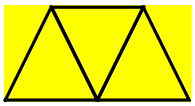	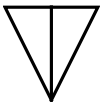	14.	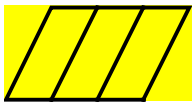	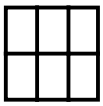
15.	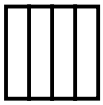	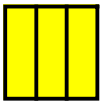	16.	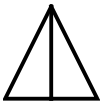	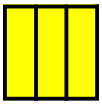
17.	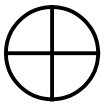	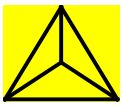	18.	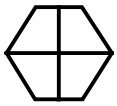	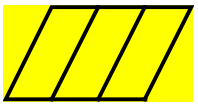
19.	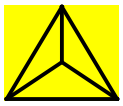	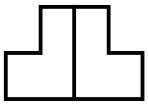	20.	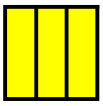	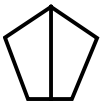
21.	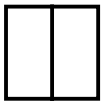	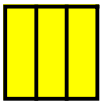	22.	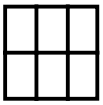	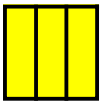
23.	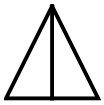	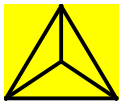	24.	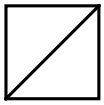	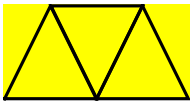

Copyright © FreeMathProgram.com All rights reserved.