Name _____ Date _____

Fractions

Skill 2 - 25E

Fourths

Directions: Circle the shapes that have four equal parts.

1.

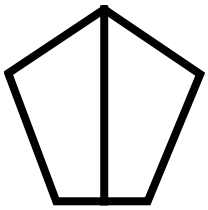

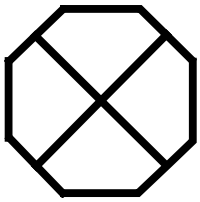

2.

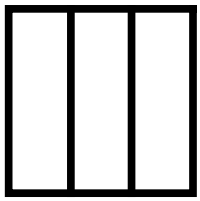

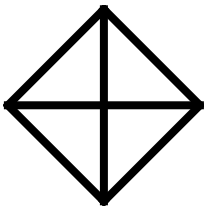

3.

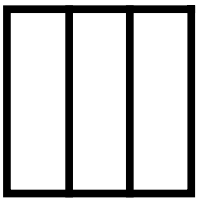

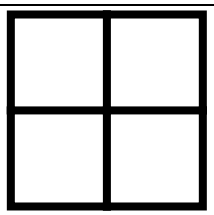

4.

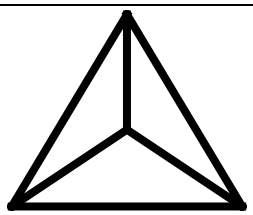

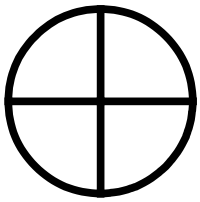

5.

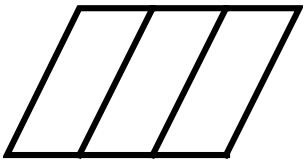

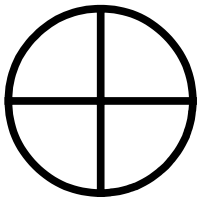

6.

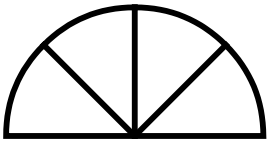

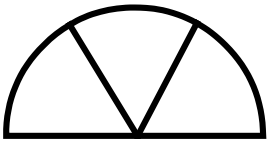

7.

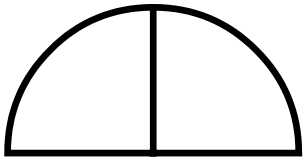

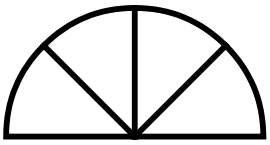

8.

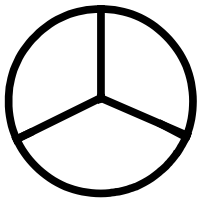

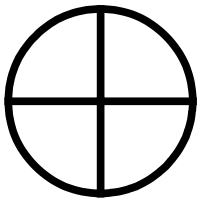

9.

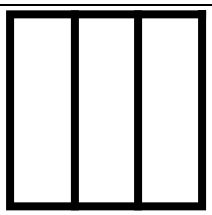

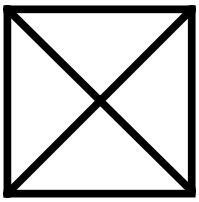

10.

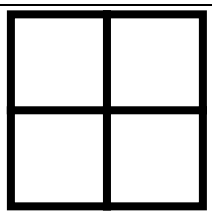

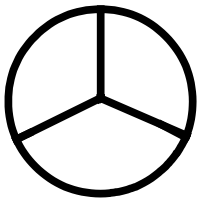

11.

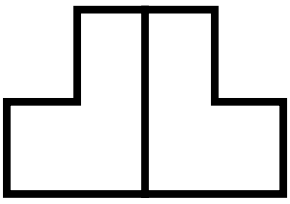

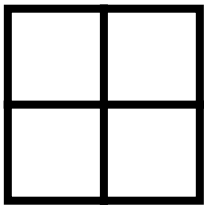

12.

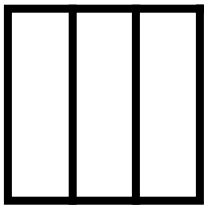

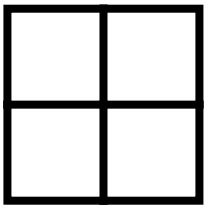

Copyright © FreeMathProgram.com All rights reserved.

Name _____ Date _____

Fractions

Skill 2 - 25E

Fourths

Directions: Circle the shapes that have four equal parts.

13.

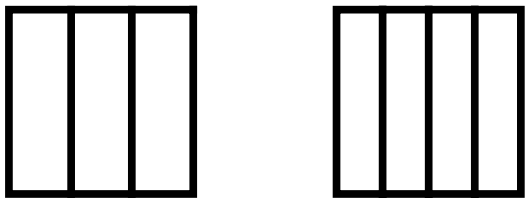

14.

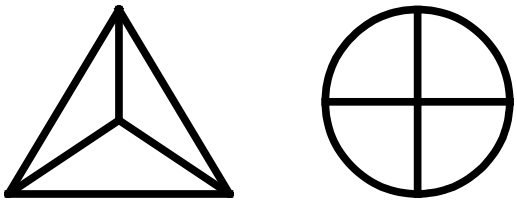

15.

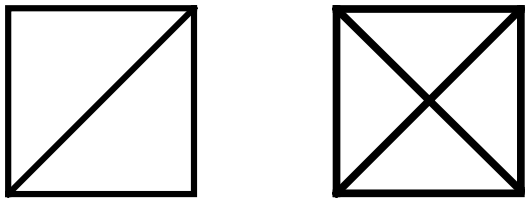

16.

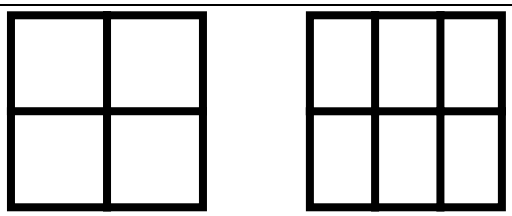

17.

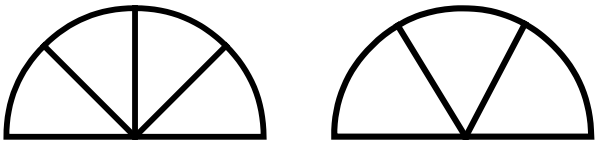

18.

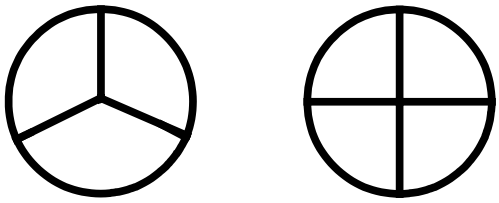

19.

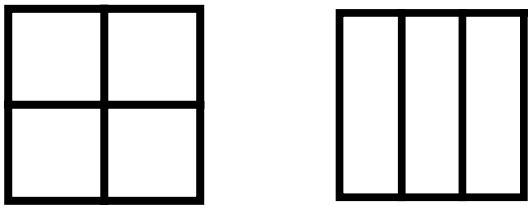

20.

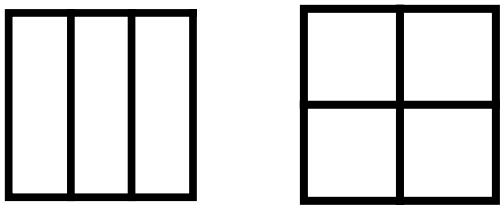

21.

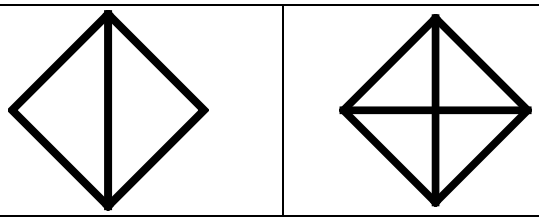

22.

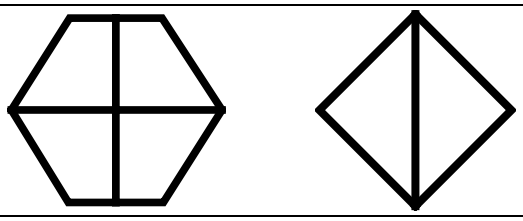

23.

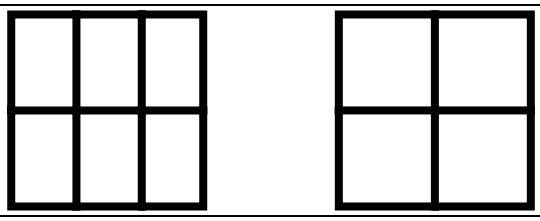

24.

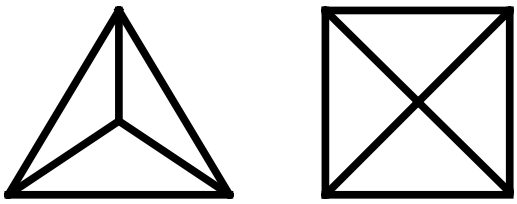

Copyright © FreeMathProgram.com All rights reserved.

Answer Key
Skill 2 - 25E

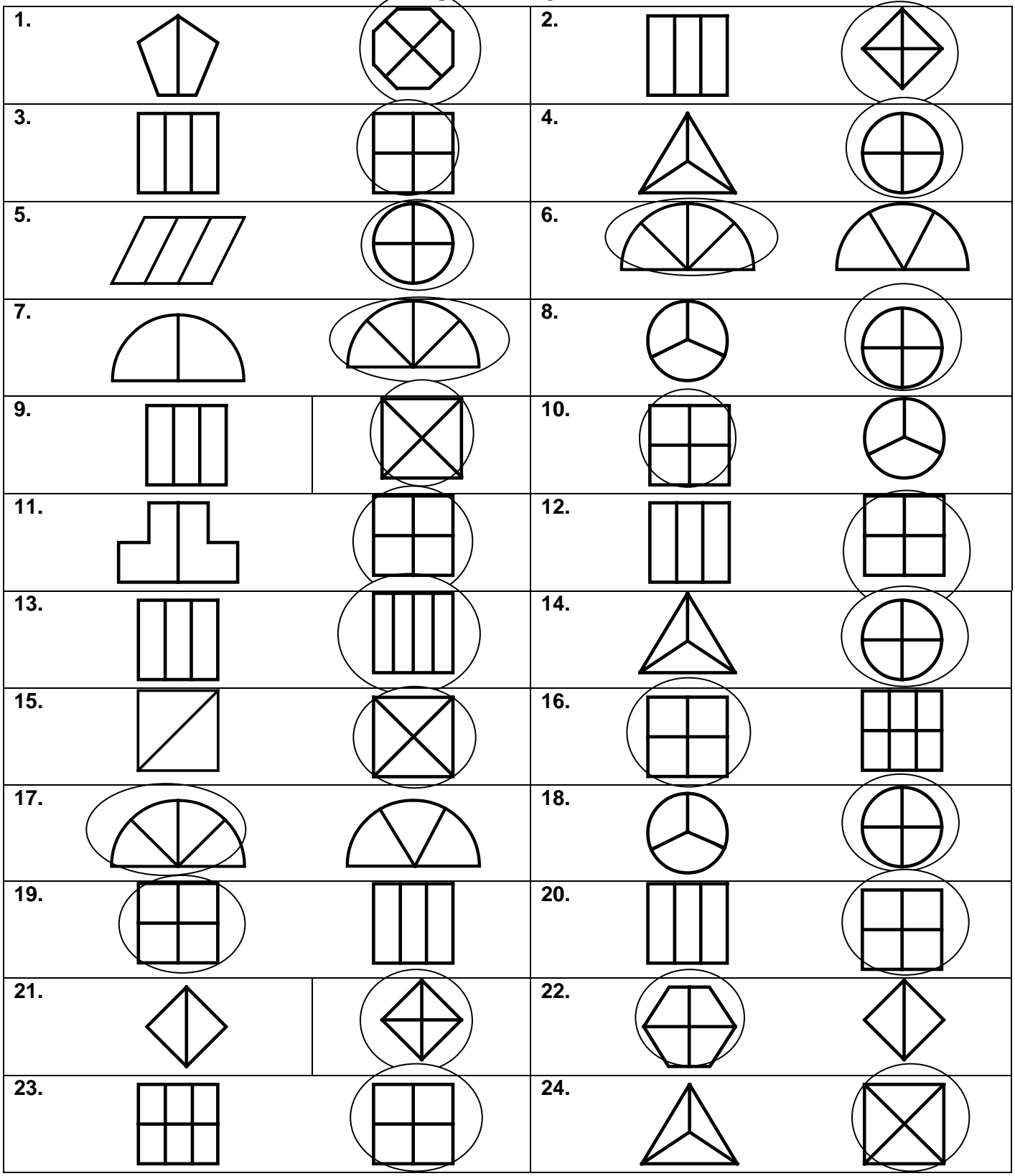

Copyright © FreeMathProgram.com All rights reserved.